Hvad er klokken? Navn:_____ Klasse:_____

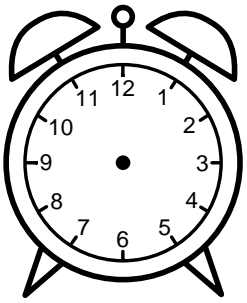

Se hvad klokken er under urene - tegn derefter de rigtige visere.

04:00

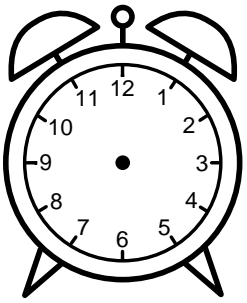

01:00

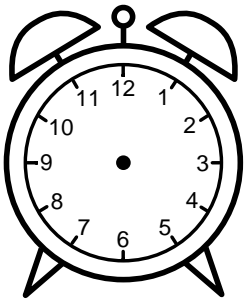

09:00

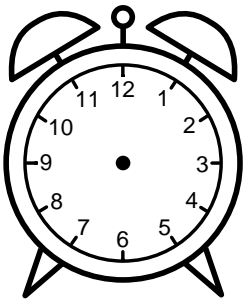

10:00

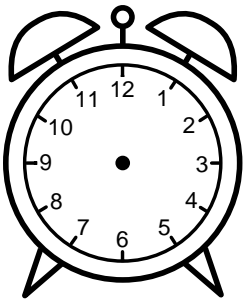

11:00

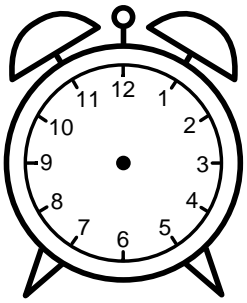

07:00

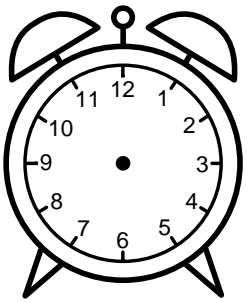

08:00

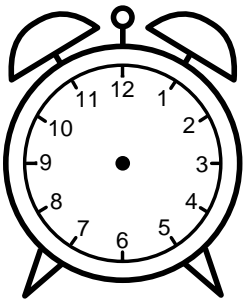

02:00

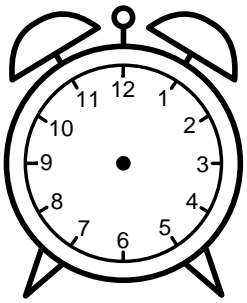

06:00

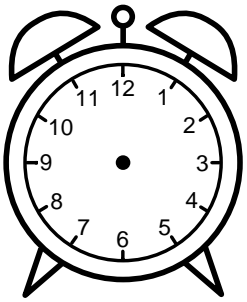

03:00

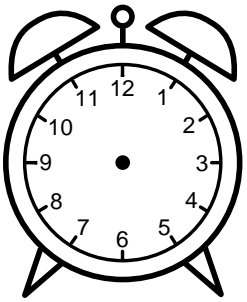

05:00

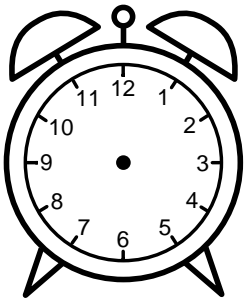

12:00

Hvad er klokken? Navn:_____ Klasse:_____

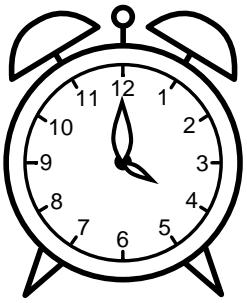

Se hvad klokken er under urene - tegn derefter de rigtige visere.

04:00

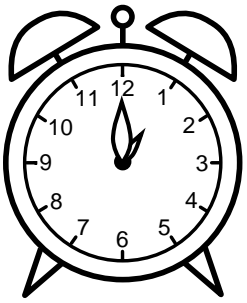

01:00

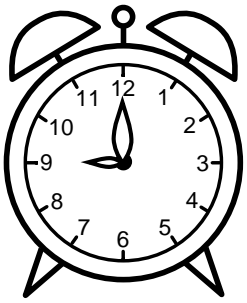

09:00

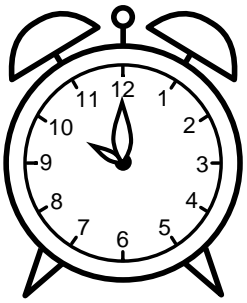

10:00

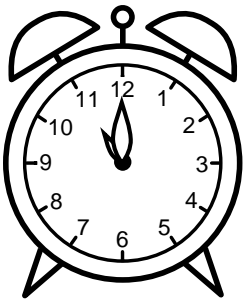

11:00

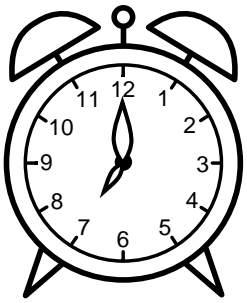

07:00

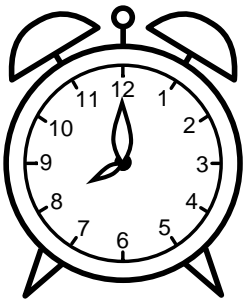

08:00

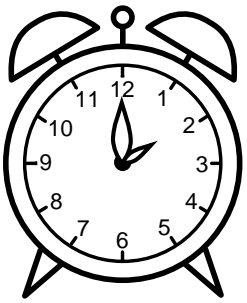

02:00

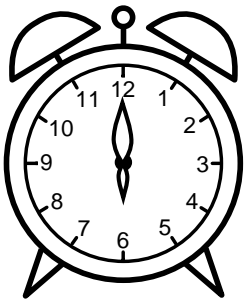

06:00

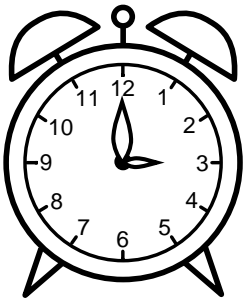

03:00

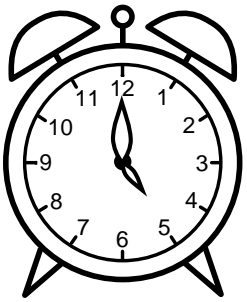

05:00

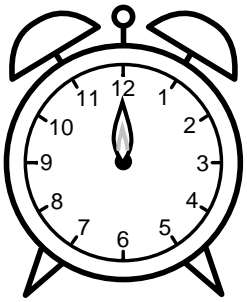

12:00

Hvad er klokken? Navn:_____ Klasse:_____

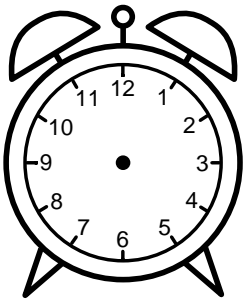

Se hvad klokken er under urene - tegn derefter de rigtige visere.

01:00

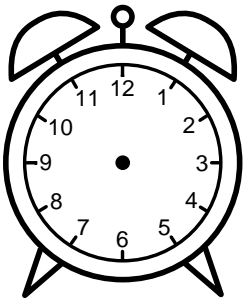

05:00

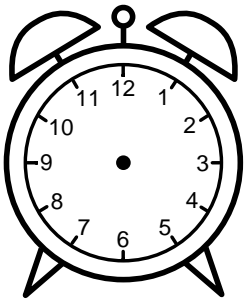

11:00

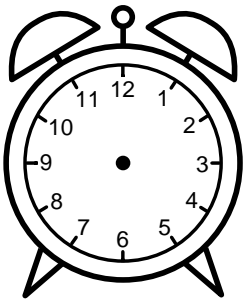

09:00

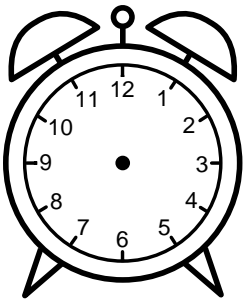

04:00

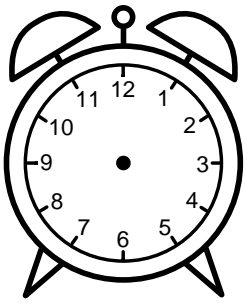

02:00

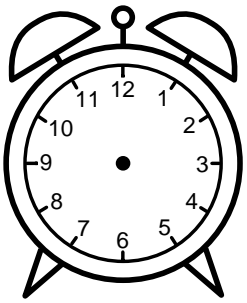

03:00

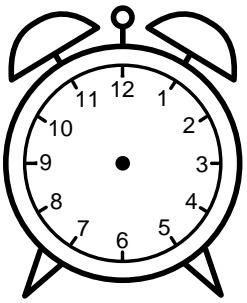

06:00

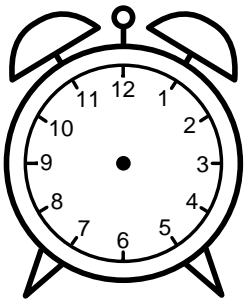

08:00

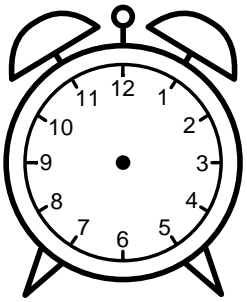

12:00

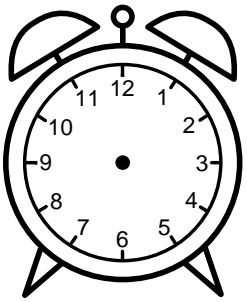

10:00

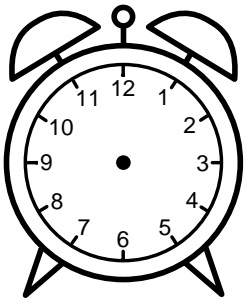

07:00

Hvad er klokken? Navn:_____ Klasse:_____

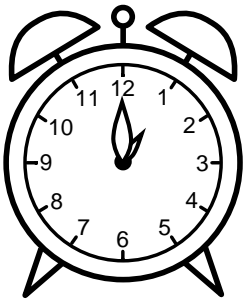

Se hvad klokken er under urene - tegn derefter de rigtige visere.

01:00

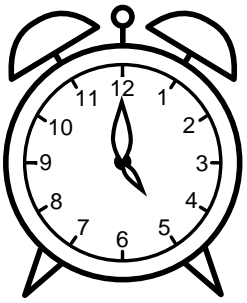

05:00

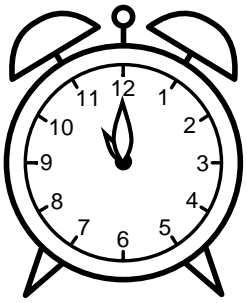

11:00

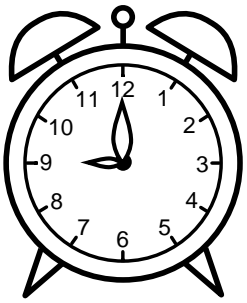

09:00

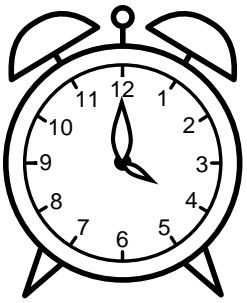

04:00

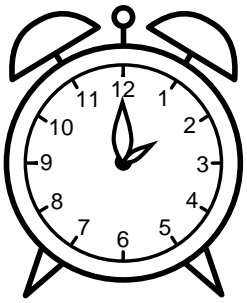

02:00

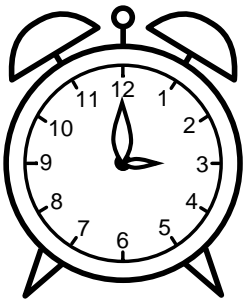

03:00

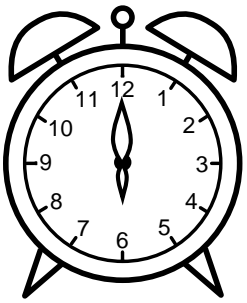

06:00

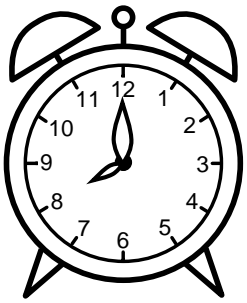

08:00

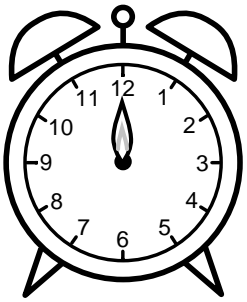

12:00

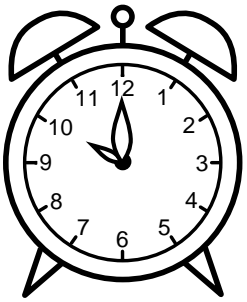

10:00

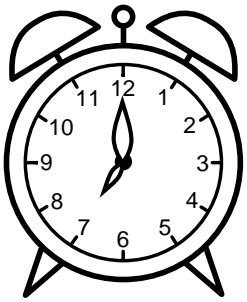

07:00

Hvad er klokken? Navn:_____ Klasse:_____

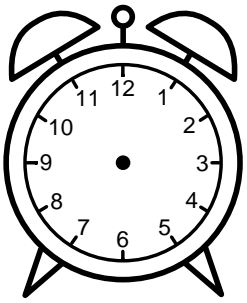

Se hvad klokken er under urene - tegn derefter de rigtige visere.

01:00

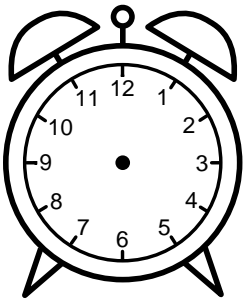

12:00

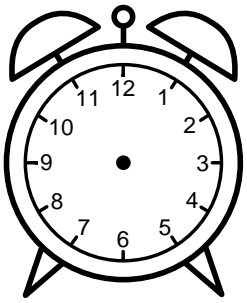

08:00

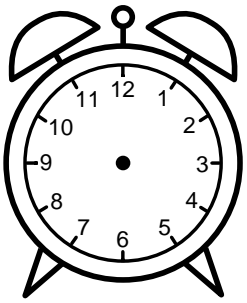

05:00

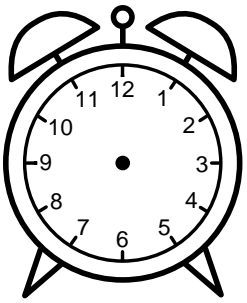

02:00

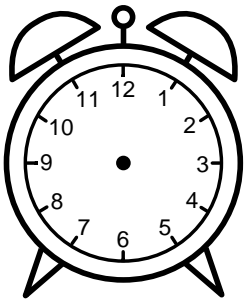

07:00

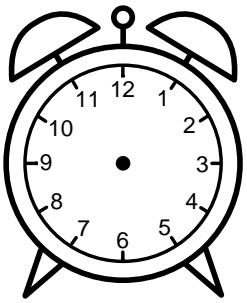

09:00

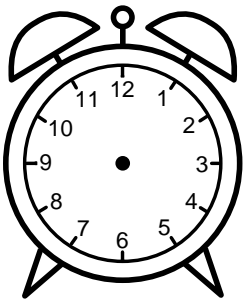

04:00

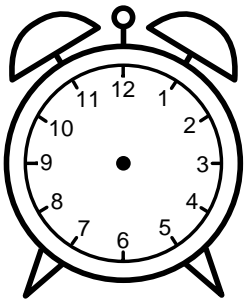

10:00

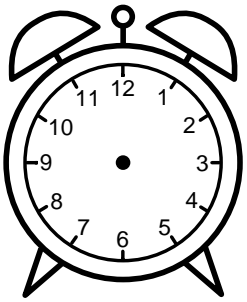

11:00

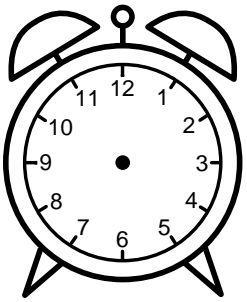

06:00

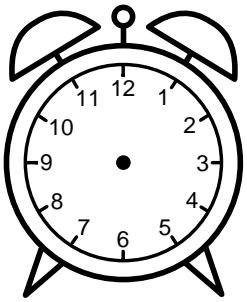

03:00

Hvad er klokken? Navn:_____ Klasse:_____

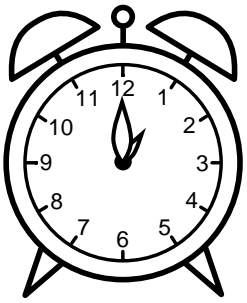

Se hvad klokken er under urene - tegn derefter de rigtige visere.

01:00

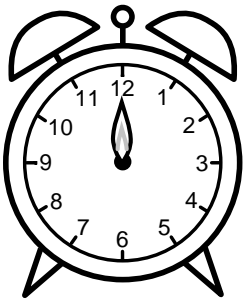

12:00

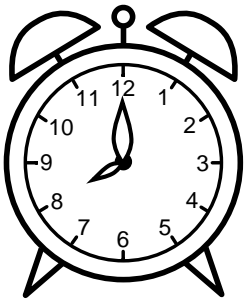

08:00

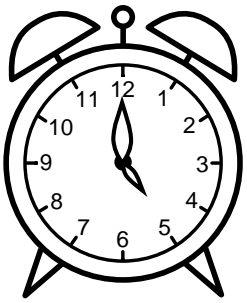

05:00

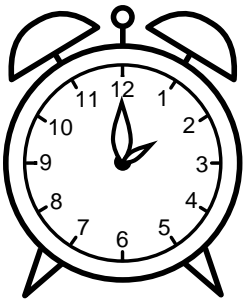

02:00

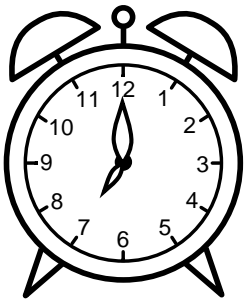

07:00

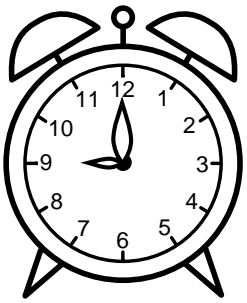

09:00

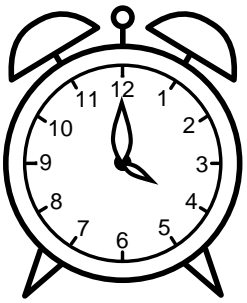

04:00

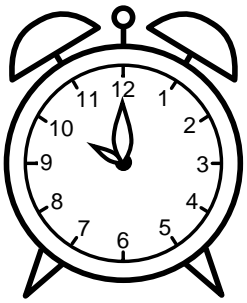

10:00

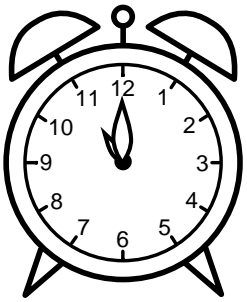

11:00

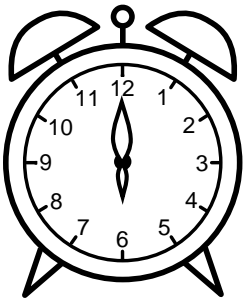

06:00

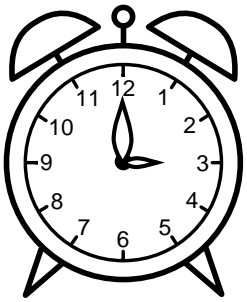

03:00

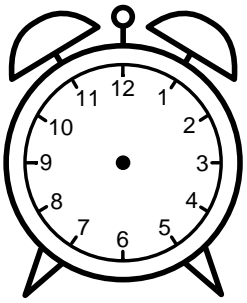

Hvad er klokken? Navn:_____ Klasse:_____

Se hvad klokken er under urene - tegn derefter de rigtige visere.

12:00

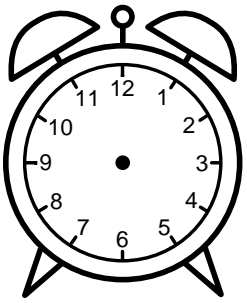

07:00

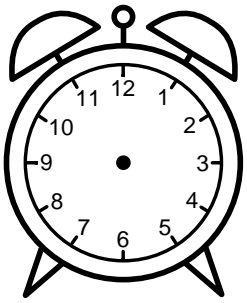

08:00

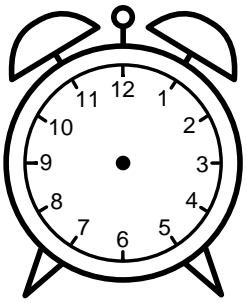

09:00

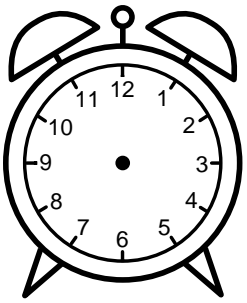

06:00

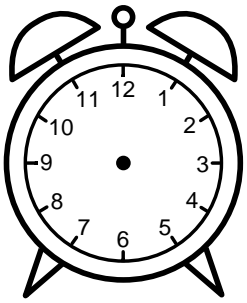

11:00

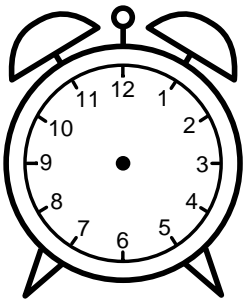

05:00

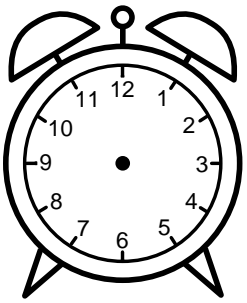

02:00

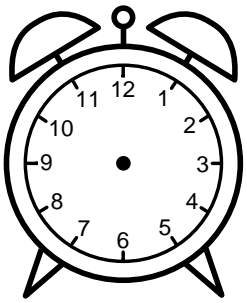

01:00

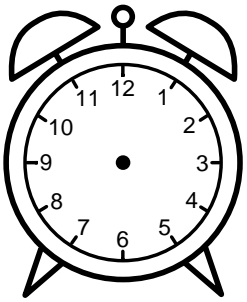

04:00

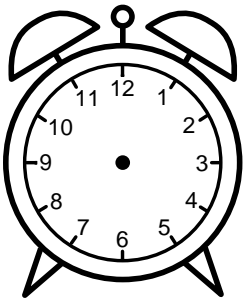

03:00

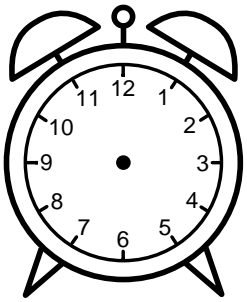

10:00

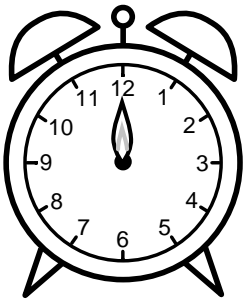

Hvad er klokken? Navn:_____ Klasse:_____

Se hvad klokken er under urene - tegn derefter de rigtige visere.

12:00

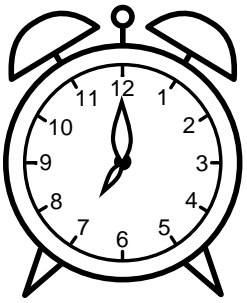

07:00

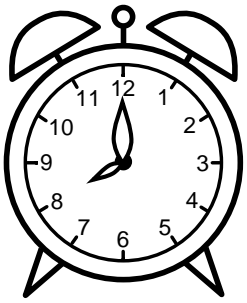

08:00

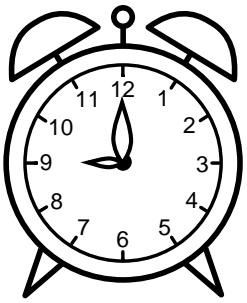

09:00

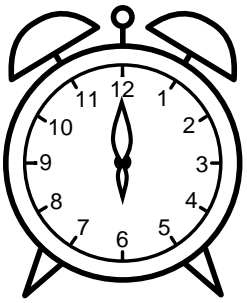

06:00

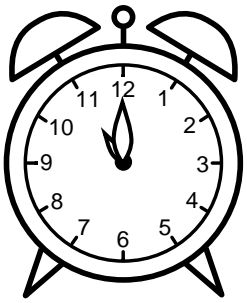

11:00

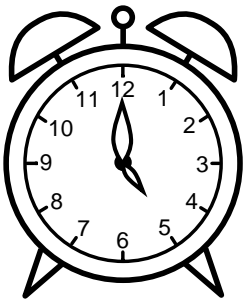

05:00

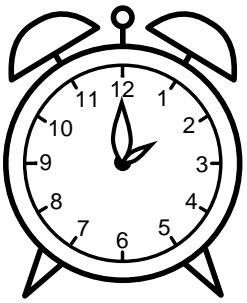

02:00

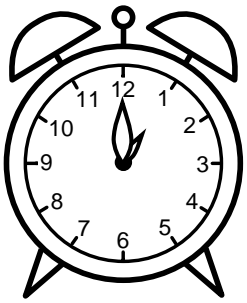

01:00

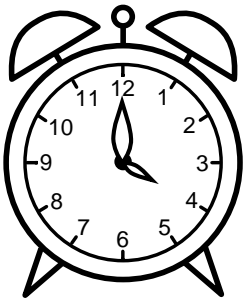

04:00

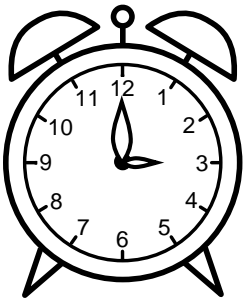

03:00

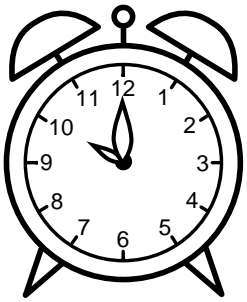

10:00

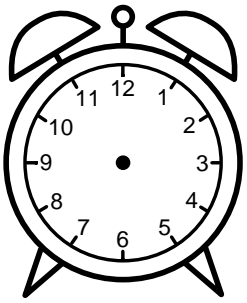

Hvad er klokken? Navn:_____ Klasse:_____

Se hvad klokken er under urene - tegn derefter de rigtige visere.

03:00

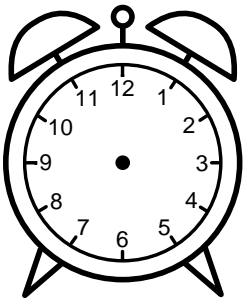

01:00

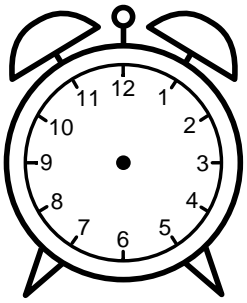

08:00

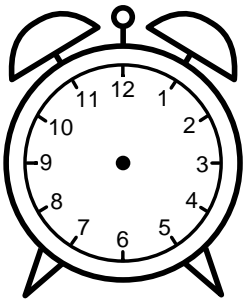

02:00

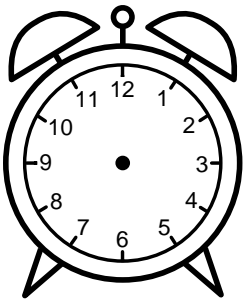

11:00

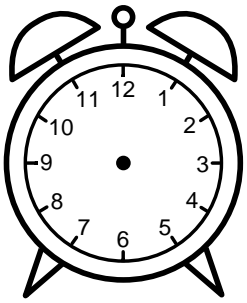

06:00

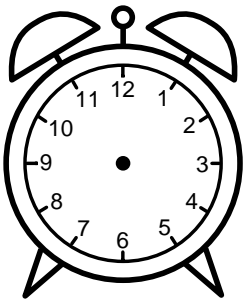

10:00

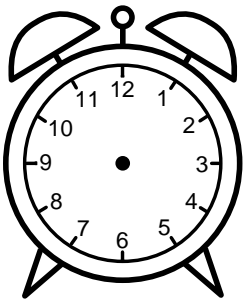

09:00

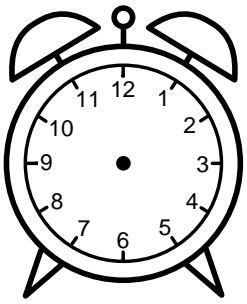

04:00

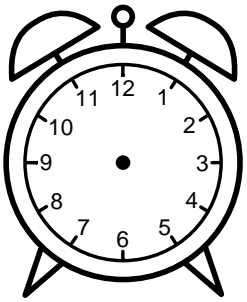

12:00

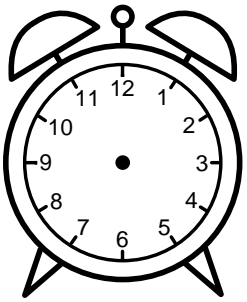

07:00

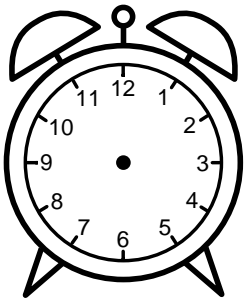

05:00

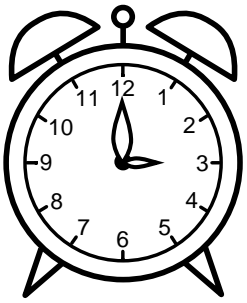

Hvad er klokken? Navn:_____ Klasse:_____

Se hvad klokken er under urene - tegn derefter de rigtige visere.

03:00

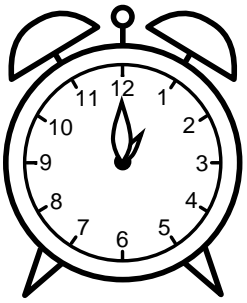

01:00

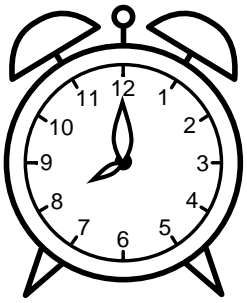

08:00

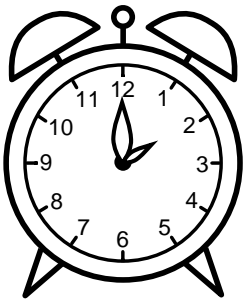

02:00

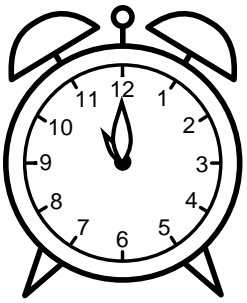

11:00

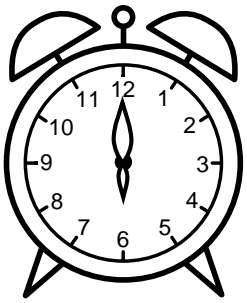

06:00

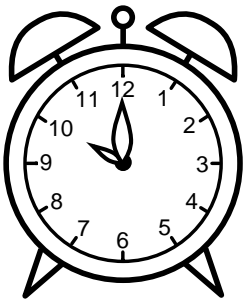

10:00

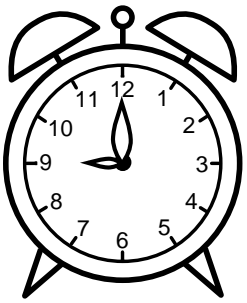

09:00

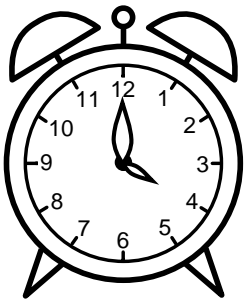

04:00

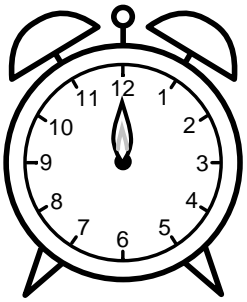

12:00

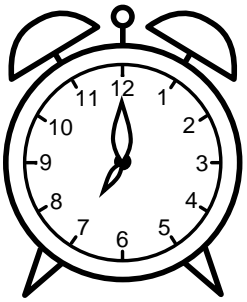

07:00

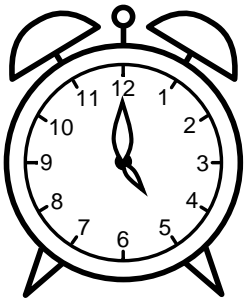

05:00

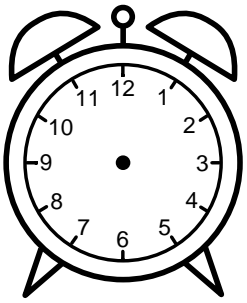

Hvad er klokken? Navn:_____ Klasse:_____

Se hvad klokken er under urene - tegn derefter de rigtige visere.

07:00

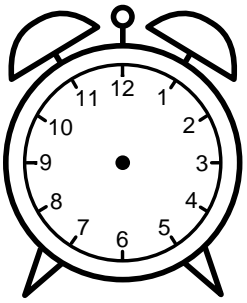

09:00

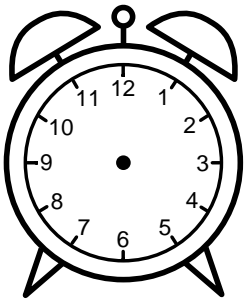

08:00

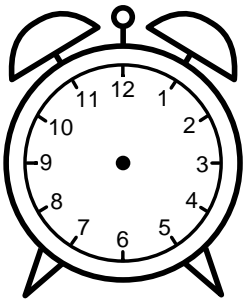

11:00

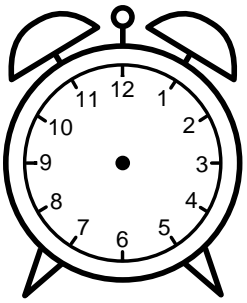

02:00

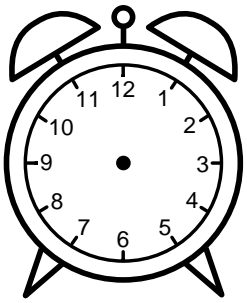

12:00

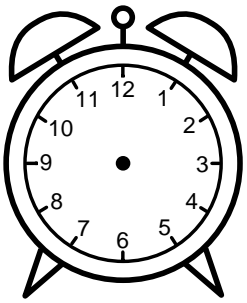

03:00

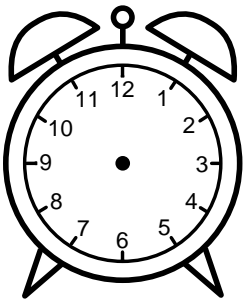

05:00

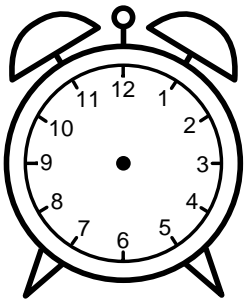

06:00

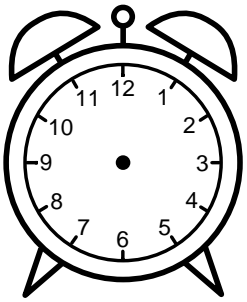

10:00

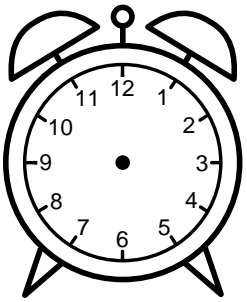

04:00

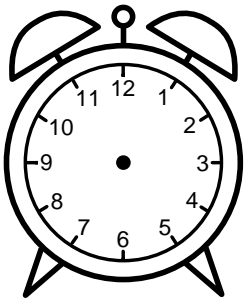

01:00

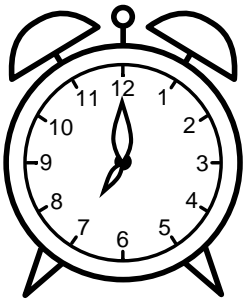

Hvad er klokken? Navn:_____ Klasse:_____

Se hvad klokken er under urene - tegn derefter de rigtige visere.

07:00

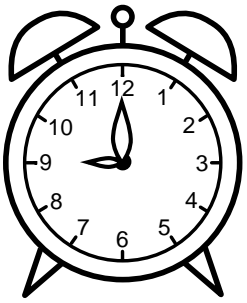

09:00

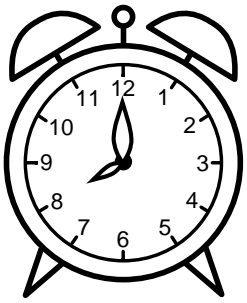

08:00

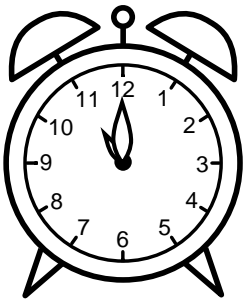

11:00

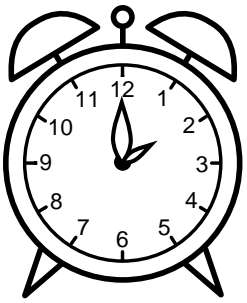

02:00

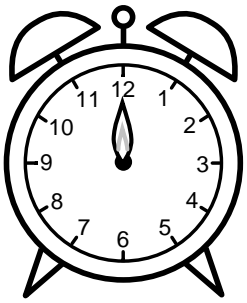

12:00

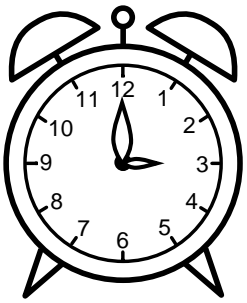

03:00

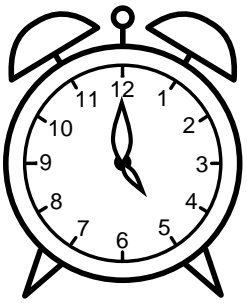

05:00

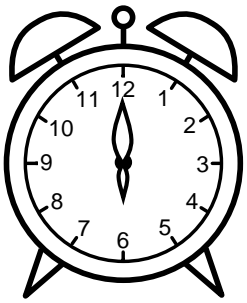

06:00

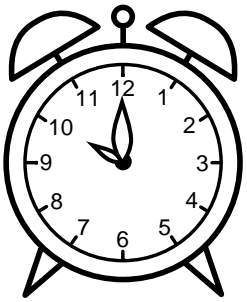

10:00

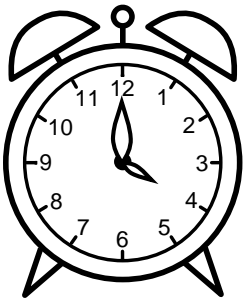

04:00

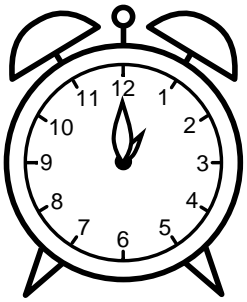

01:00

Hvad er klokken? Navn:_____ Klasse:_____

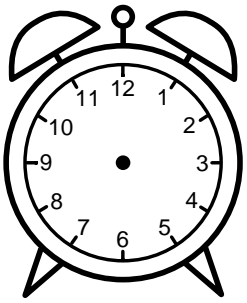

Se hvad klokken er under urene - tegn derefter de rigtige visere.

01:00

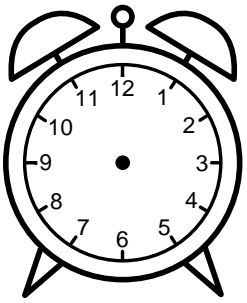

03:00

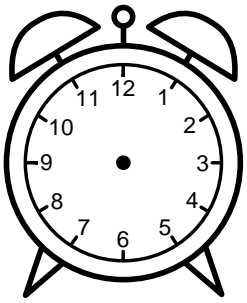

11:00

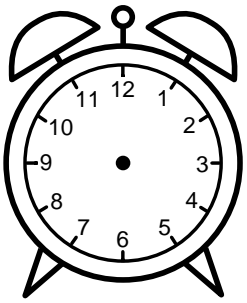

10:00

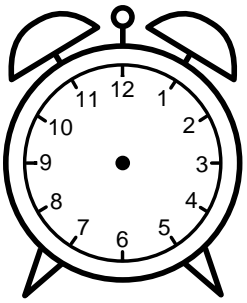

06:00

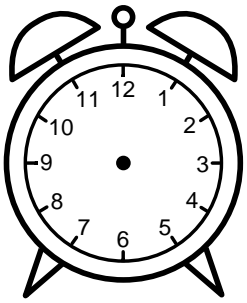

05:00

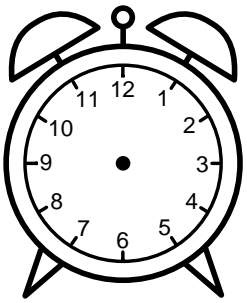

04:00

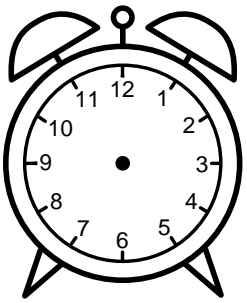

02:00

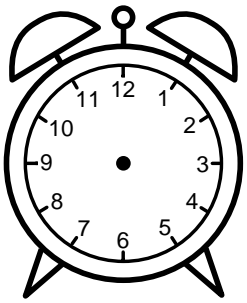

12:00

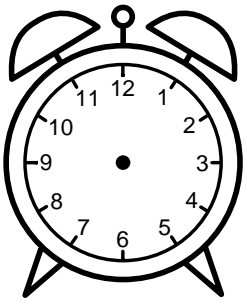

07:00

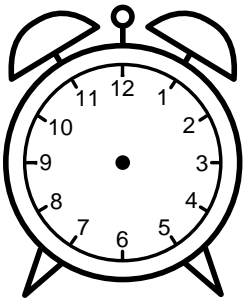

09:00

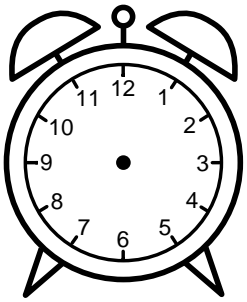

08:00

Hvad er klokken? Navn:_____ Klasse:_____

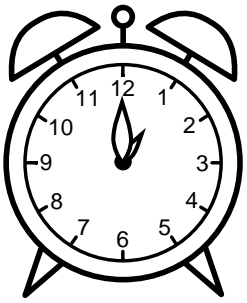

Se hvad klokken er under urene - tegn derefter de rigtige visere.

01:00

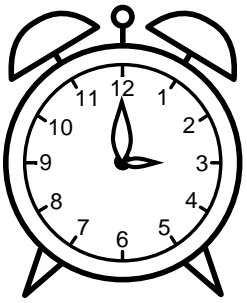

03:00

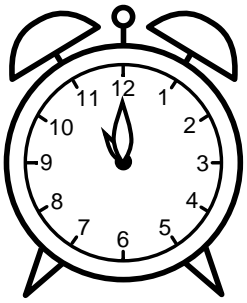

11:00

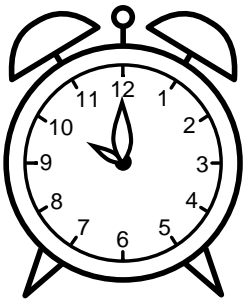

10:00

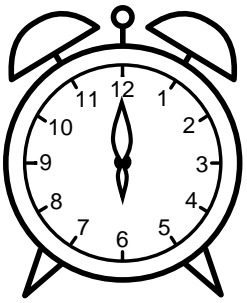

06:00

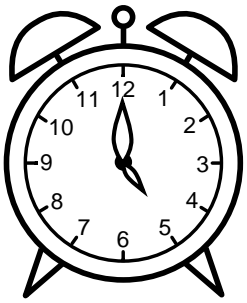

05:00

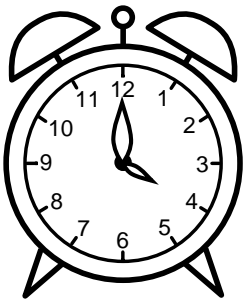

04:00

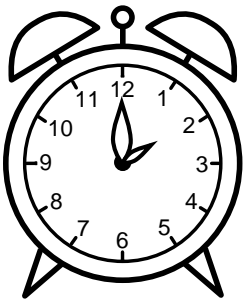

02:00

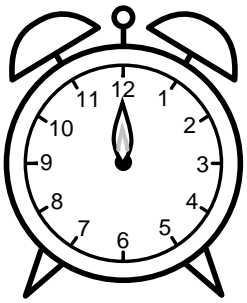

12:00

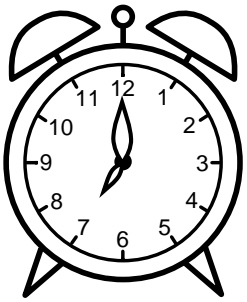

07:00

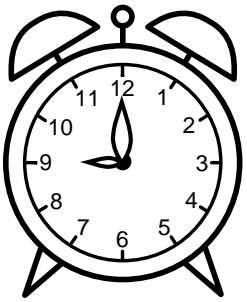

09:00

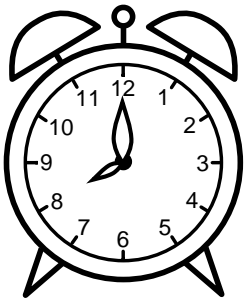

08:00

Hvad er klokken? Navn:_____ Klasse:_____

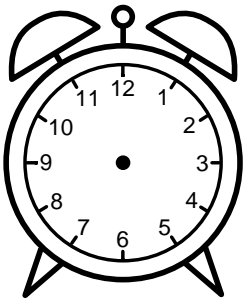

Se hvad klokken er under urene - tegn derefter de rigtige visere.

01:00

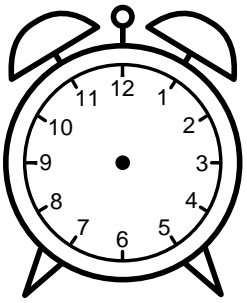

02:00

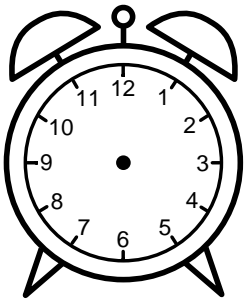

08:00

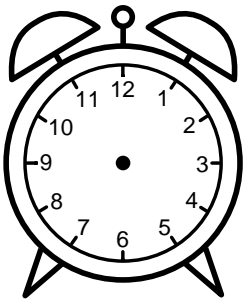

06:00

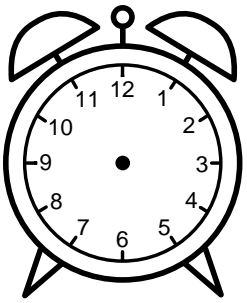

12:00

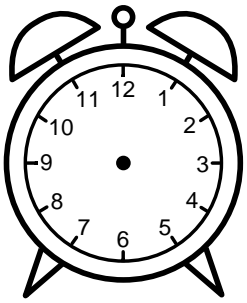

11:00

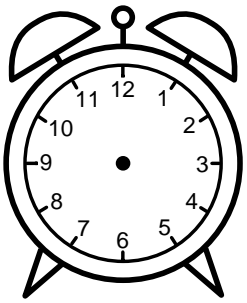

04:00

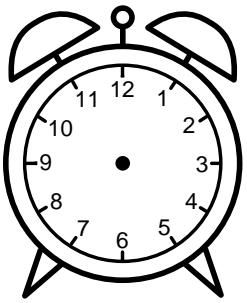

07:00

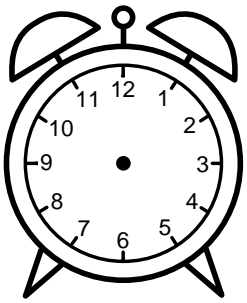

10:00

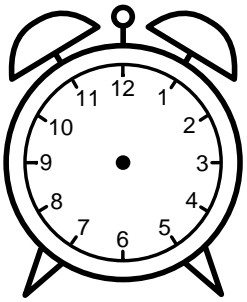

09:00

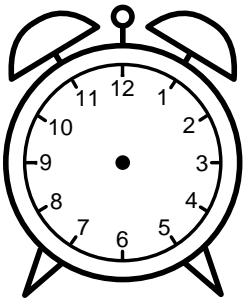

05:00

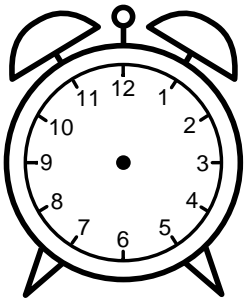

03:00

Hvad er klokken? Navn:_____ Klasse:_____

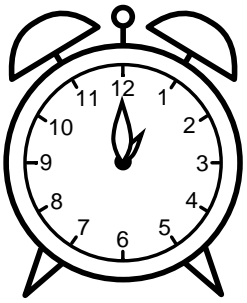

Se hvad klokken er under urene - tegn derefter de rigtige visere.

01:00

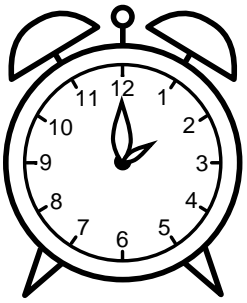

02:00

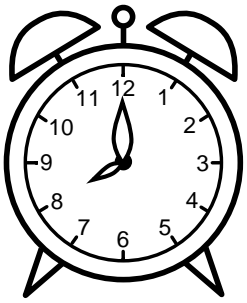

08:00

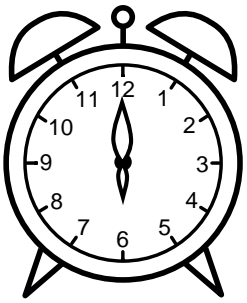

06:00

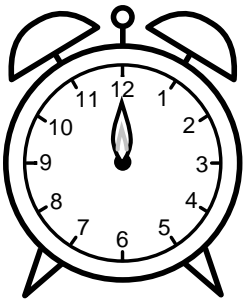

12:00

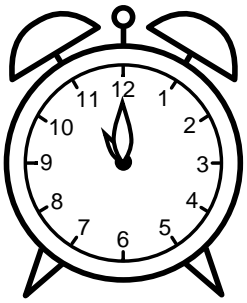

11:00

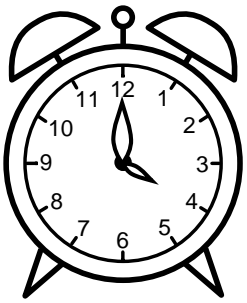

04:00

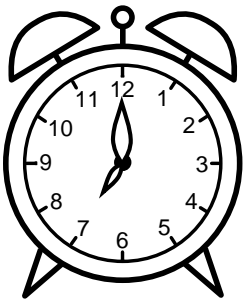

07:00

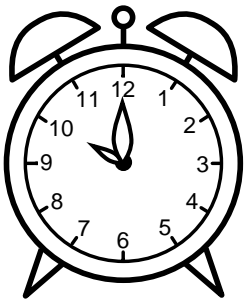

10:00

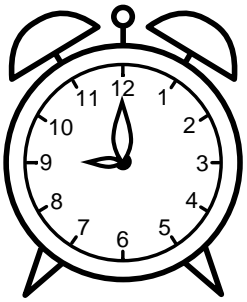

09:00

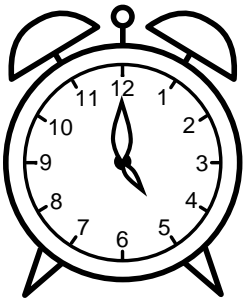

05:00

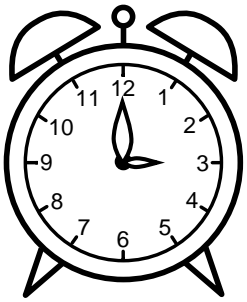

03:00

Hvad er klokken? Navn:_____ Klasse:_____

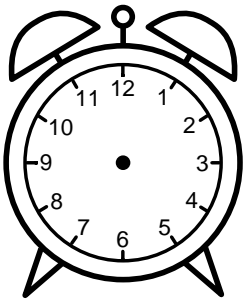

Se hvad klokken er under urene - tegn derefter de rigtige visere.

04:00

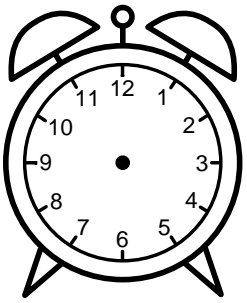

06:00

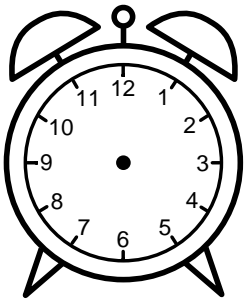

08:00

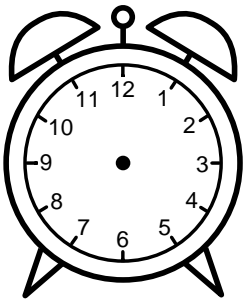

12:00

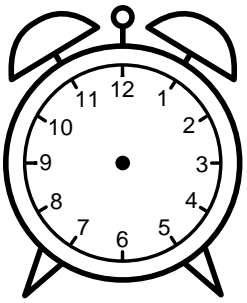

09:00

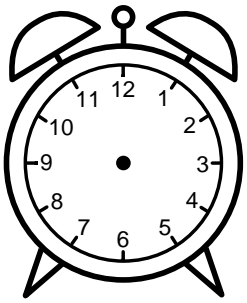

05:00

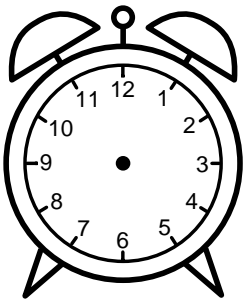

07:00

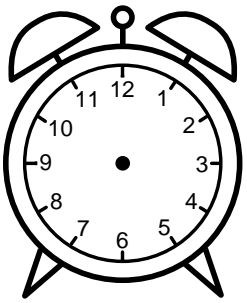

10:00

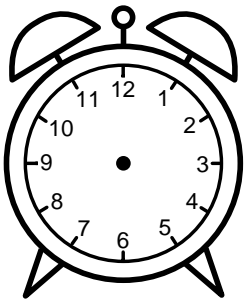

02:00

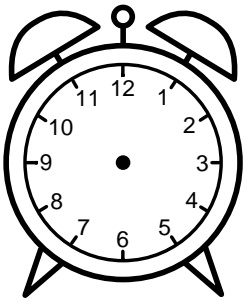

03:00

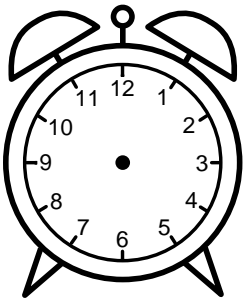

01:00

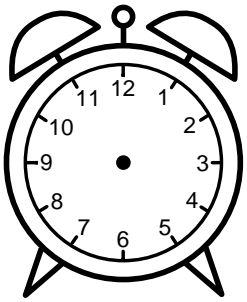

11:00

Hvad er klokken? Navn:_____ Klasse:_____

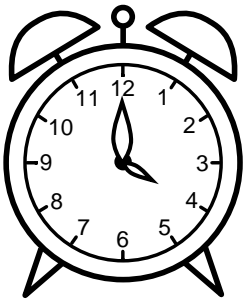

Se hvad klokken er under urene - tegn derefter de rigtige visere.

04:00

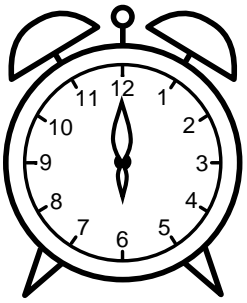

06:00

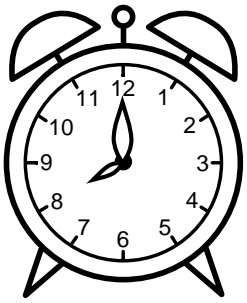

08:00

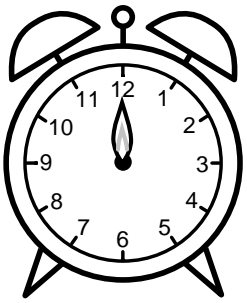

12:00

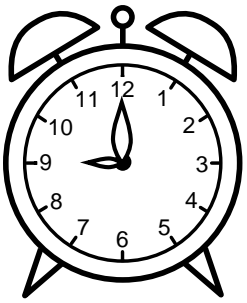

09:00

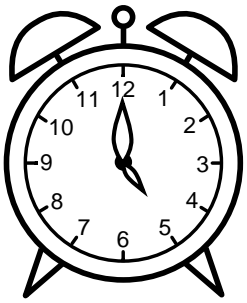

05:00

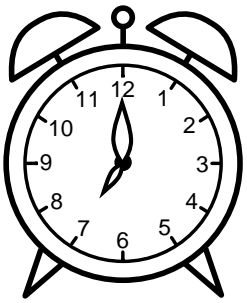

07:00

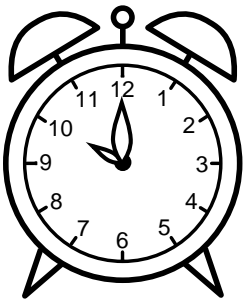

10:00

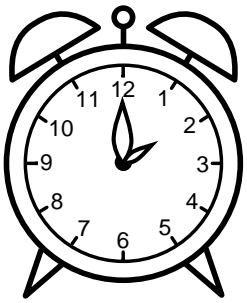

02:00

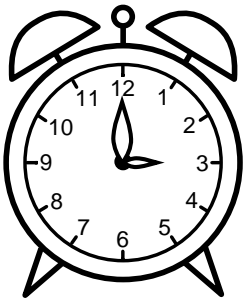

03:00

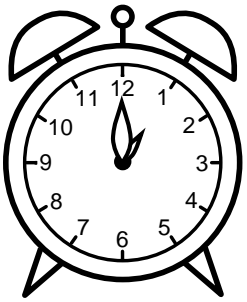

01:00

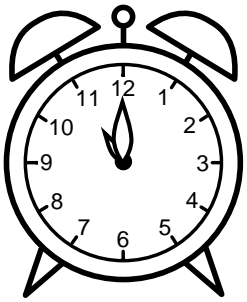

11:00

Hvad er klokken? Navn:_____ Klasse:_____

Se hvad klokken er under urene - tegn derefter de rigtige visere.

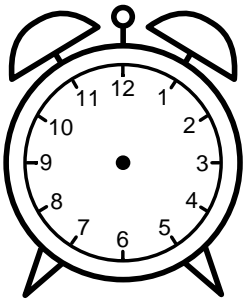

01:00

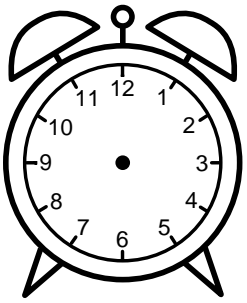

11:00

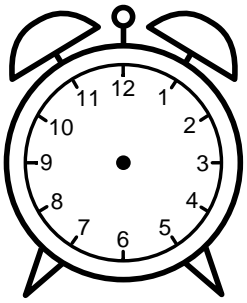

08:00

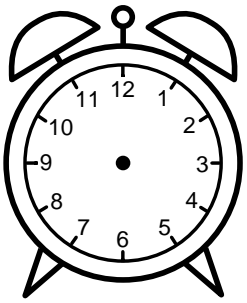

02:00

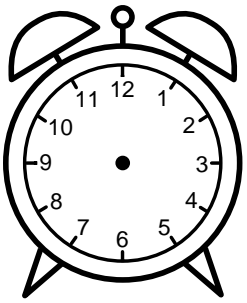

05:00

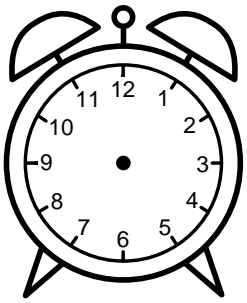

10:00

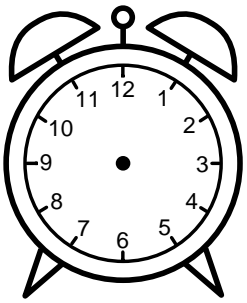

09:00

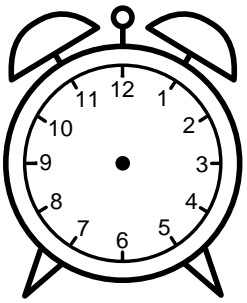

03:00

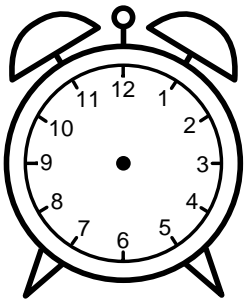

04:00

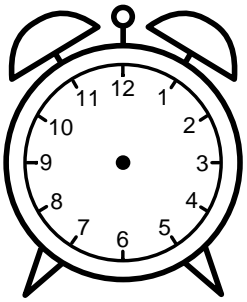

07:00

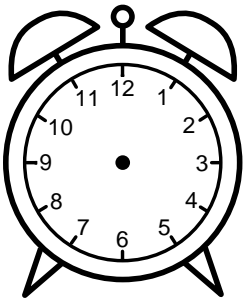

12:00

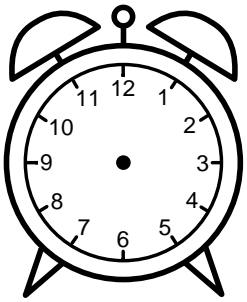

06:00

Hvad er klokken? Navn:_____ Klasse:_____

Se hvad klokken er under urene - tegn derefter de rigtige visere.

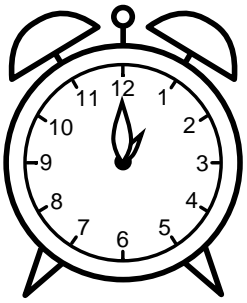

01:00

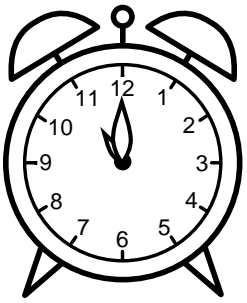

11:00

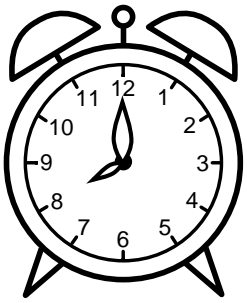

08:00

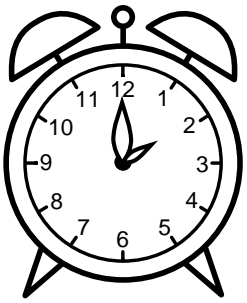

02:00

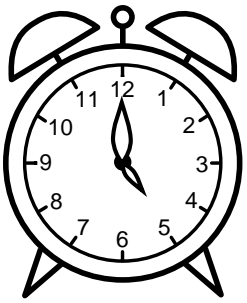

05:00

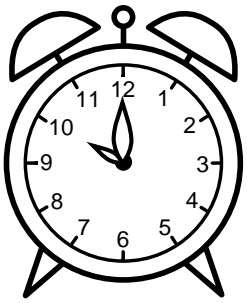

10:00

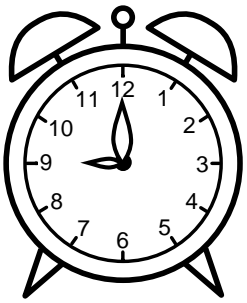

09:00

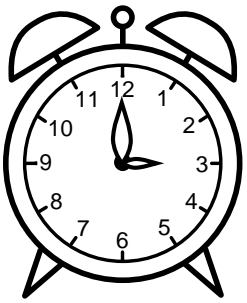

03:00

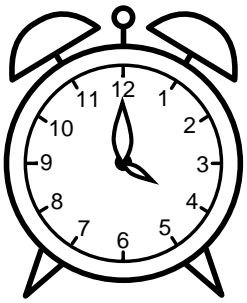

04:00

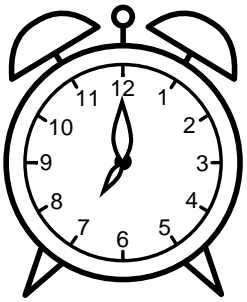

07:00

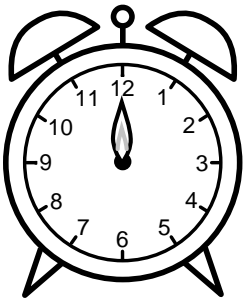

12:00

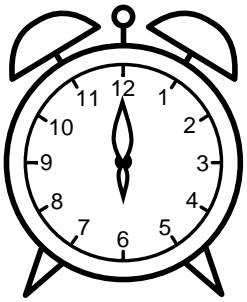

06:00

Hvad er klokken? Navn:_____ Klasse:_____

Se hvad klokken er under urene - tegn derefter de rigtige visere.

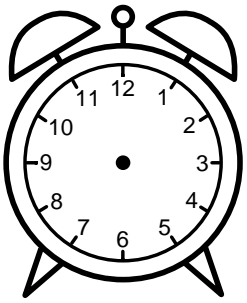

07:00

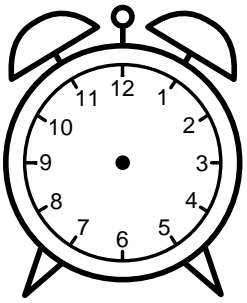

11:00

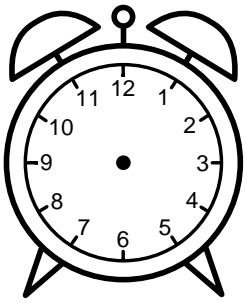

08:00

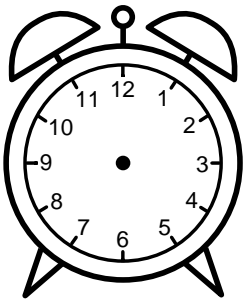

05:00

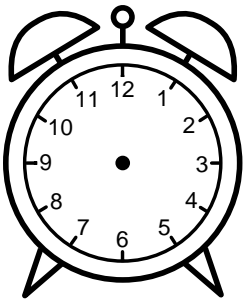

03:00

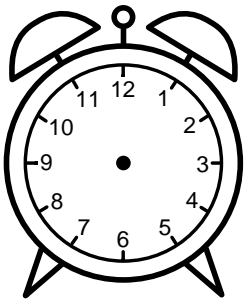

04:00

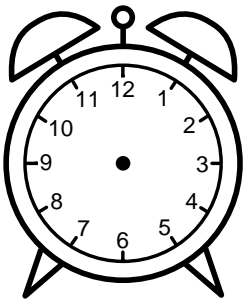

09:00

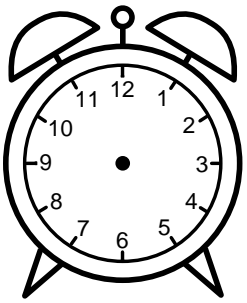

12:00

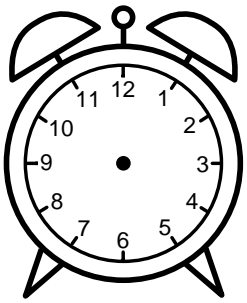

06:00

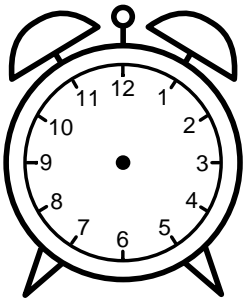

10:00

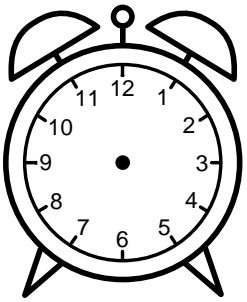

02:00

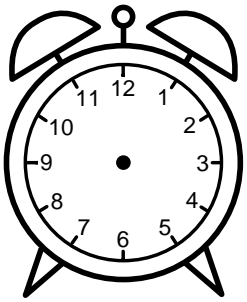

01:00

Hvad er klokken? Navn:_____ Klasse:_____

Se hvad klokken er under urene - tegn derefter de rigtige visere.

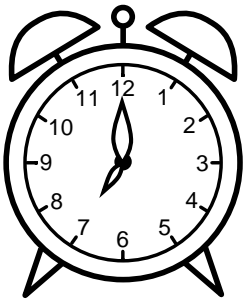

07:00

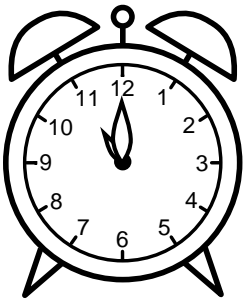

11:00

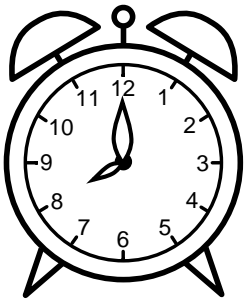

08:00

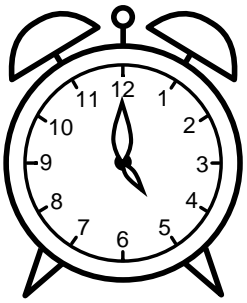

05:00

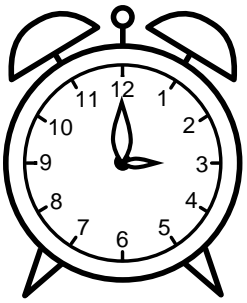

03:00

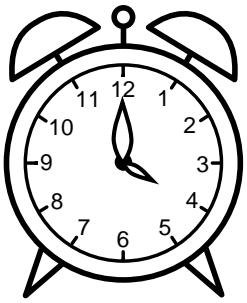

04:00

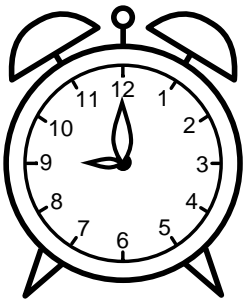

09:00

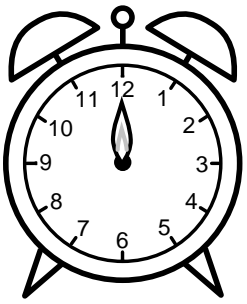

12:00

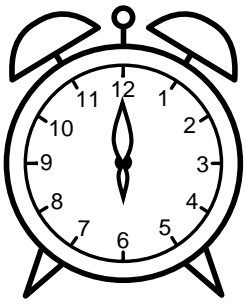

06:00

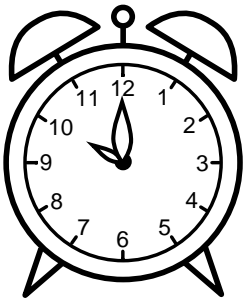

10:00

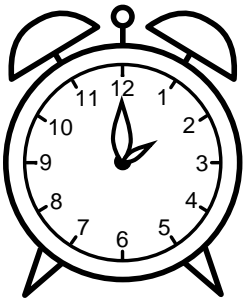

02:00

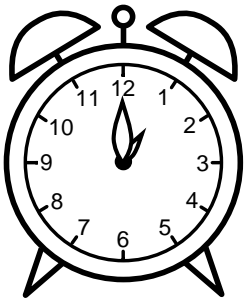

01:00

Hvad er klokken? Navn:_____ Klasse:_____

Se hvad klokken er under urene - tegn derefter de rigtige visere.

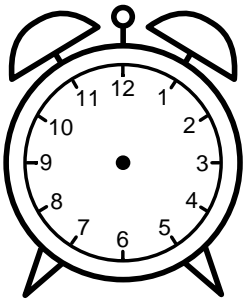

03:00

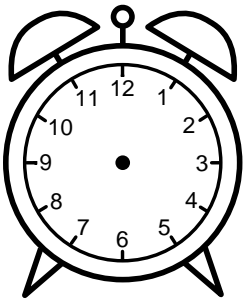

02:00

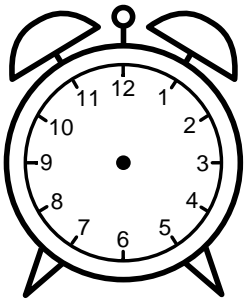

08:00

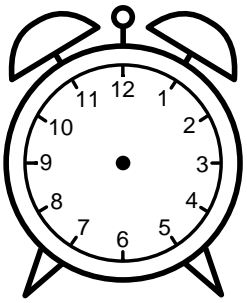

10:00

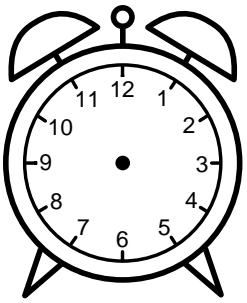

01:00

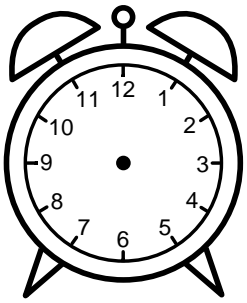

11:00

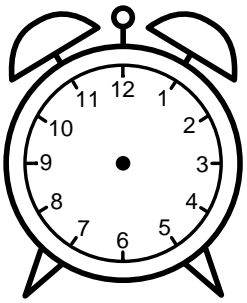

06:00

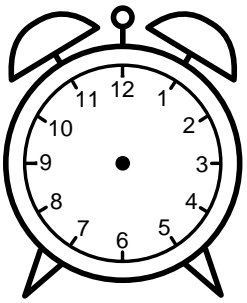

05:00

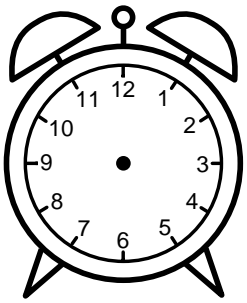

12:00

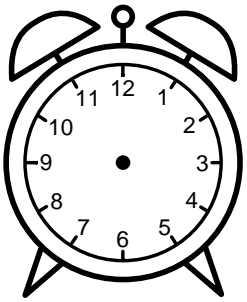

04:00

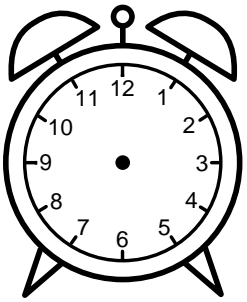

07:00

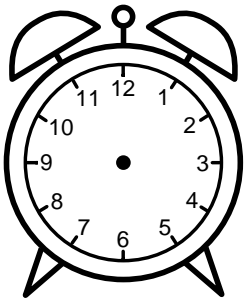

09:00

Hvad er klokken? Navn:_____ Klasse:_____

Se hvad klokken er under urene - tegn derefter de rigtige visere.

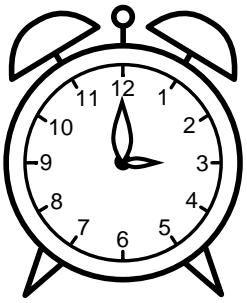

03:00

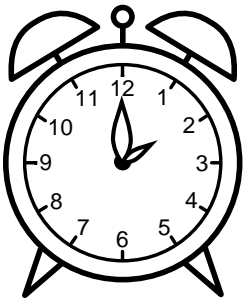

02:00

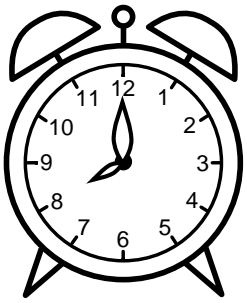

08:00

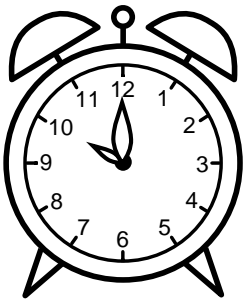

10:00

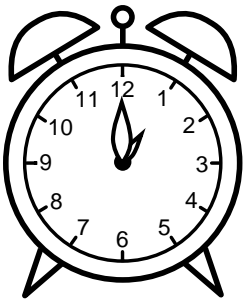

01:00

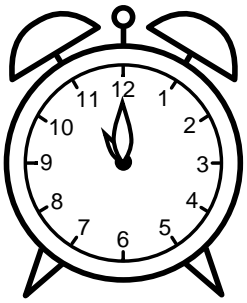

11:00

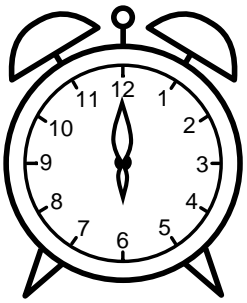

06:00

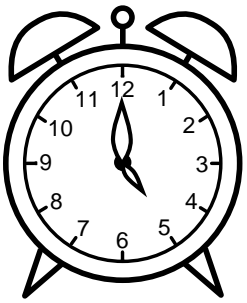

05:00

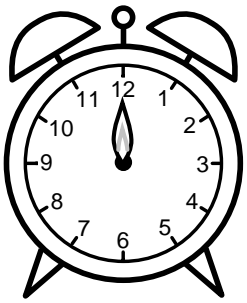

12:00

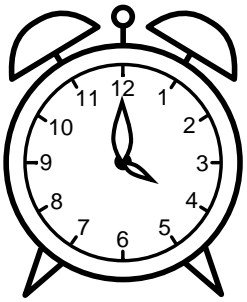

04:00

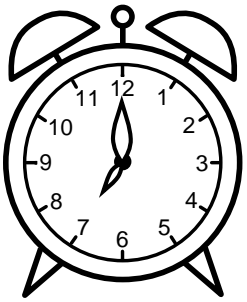

07:00

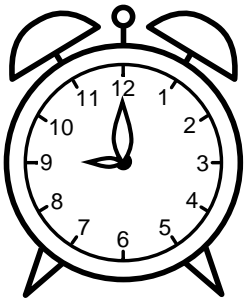

09:00

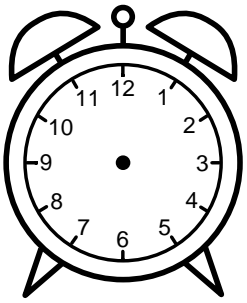

Hvad er klokken? Navn:_____ Klasse:_____

Se hvad klokken er under urene - tegn derefter de rigtige visere.

07:00

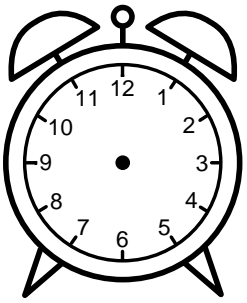

06:00

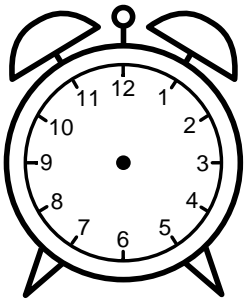

08:00

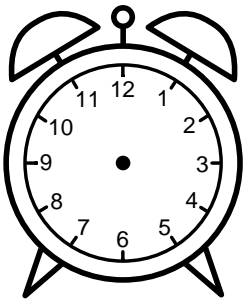

02:00

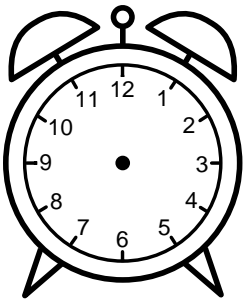

05:00

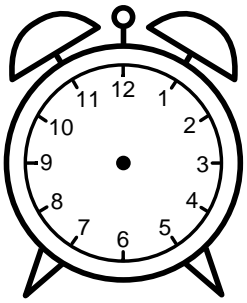

12:00

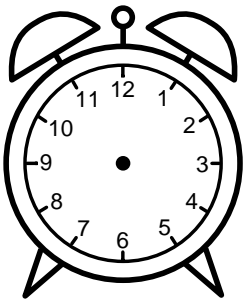

10:00

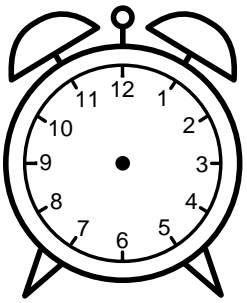

09:00

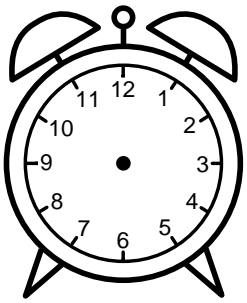

11:00

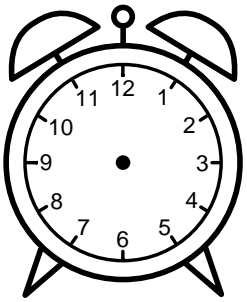

01:00

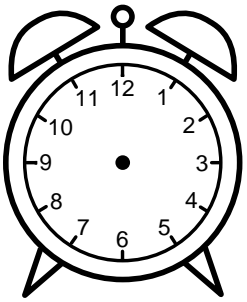

03:00

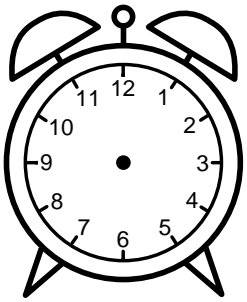

04:00

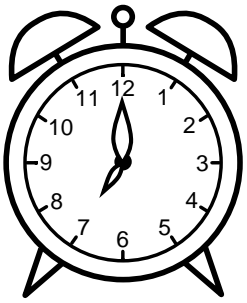

Hvad er klokken? Navn:_____ Klasse:_____

Se hvad klokken er under urene - tegn derefter de rigtige visere.

07:00

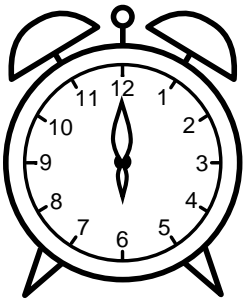

06:00

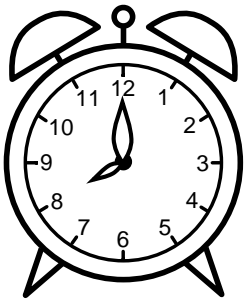

08:00

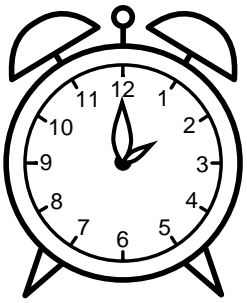

02:00

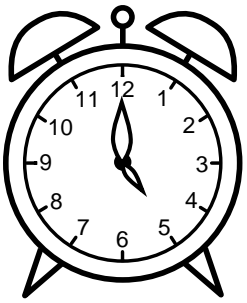

05:00

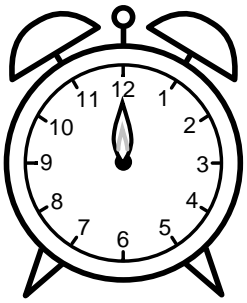

12:00

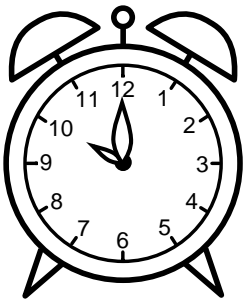

10:00

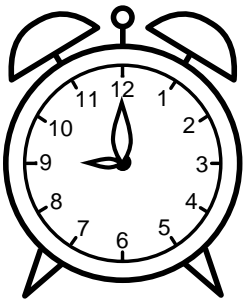

09:00

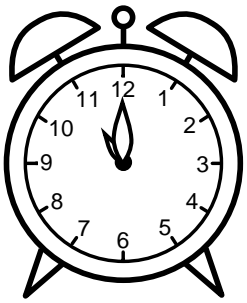

11:00

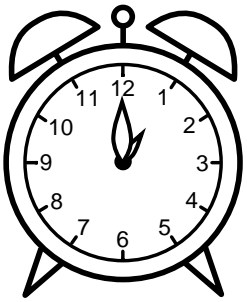

01:00

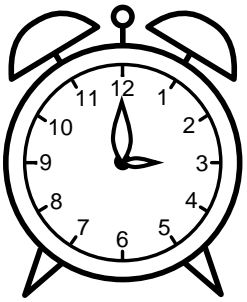

03:00

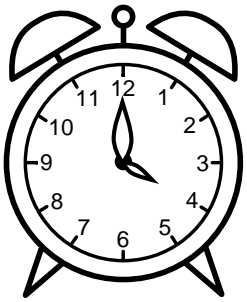

04:00

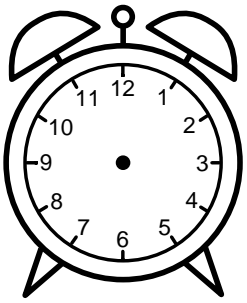

Hvad er klokken? Navn:_____ Klasse:_____

Se hvad klokken er under urene - tegn derefter de rigtige visere.

05:00

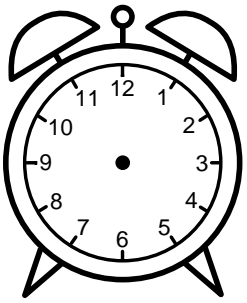

04:00

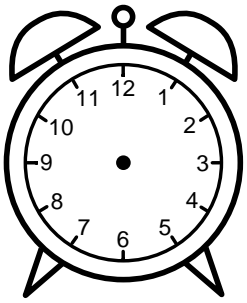

08:00

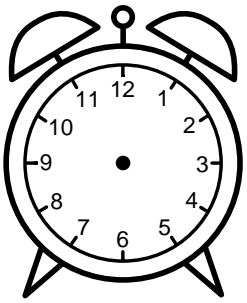

12:00

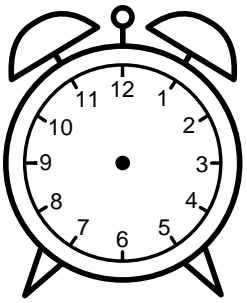

03:00

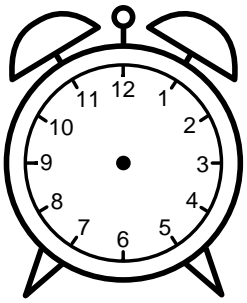

09:00

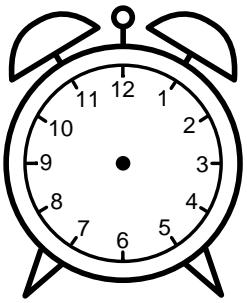

06:00

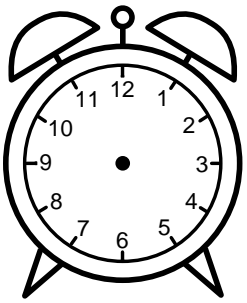

01:00

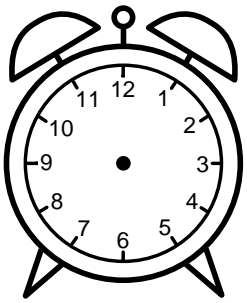

02:00

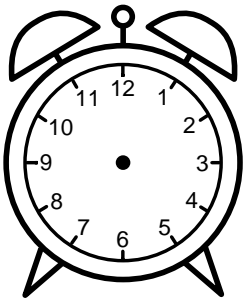

07:00

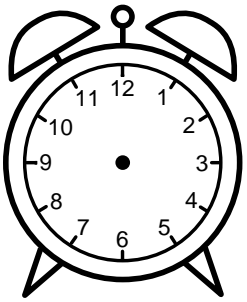

10:00

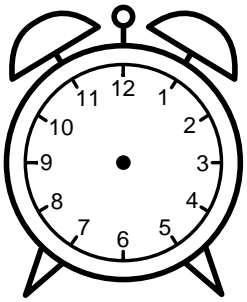

11:00

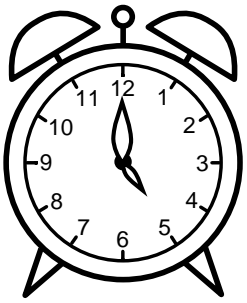

Hvad er klokken? Navn:_____ Klasse:_____

Se hvad klokken er under urene - tegn derefter de rigtige visere.

05:00

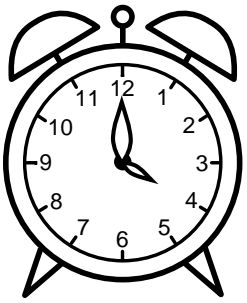

04:00

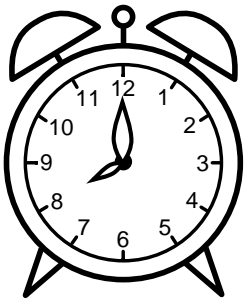

08:00

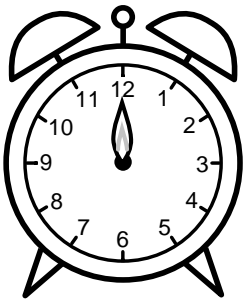

12:00

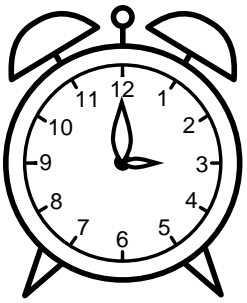

03:00

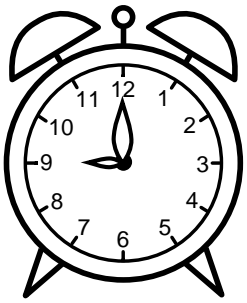

09:00

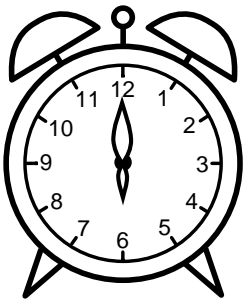

06:00

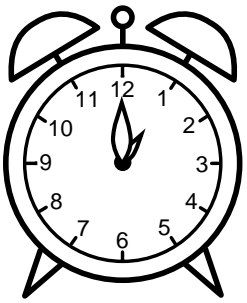

01:00

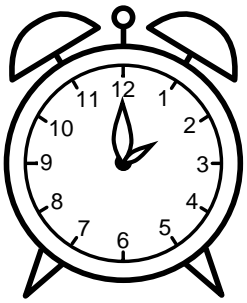

02:00

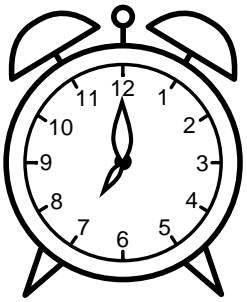

07:00

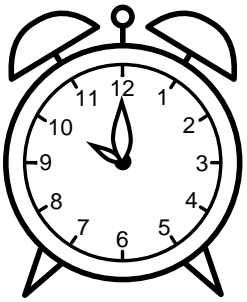

10:00

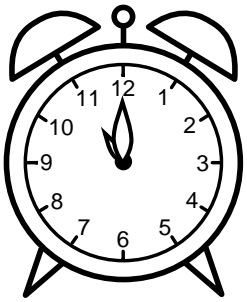

11:00

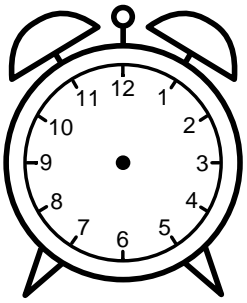

Hvad er klokken? Navn:_____ Klasse:_____

Se hvad klokken er under urene - tegn derefter de rigtige visere.

12:00

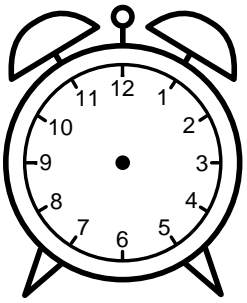

10:00

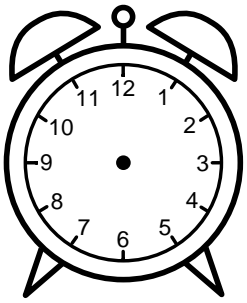

08:00

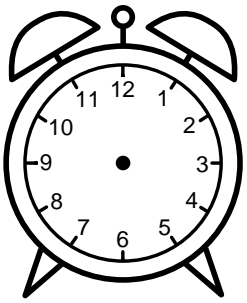

05:00

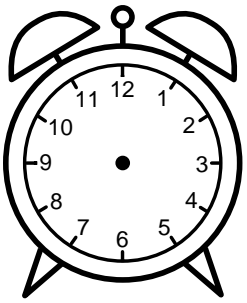

01:00

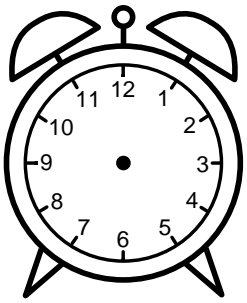

03:00

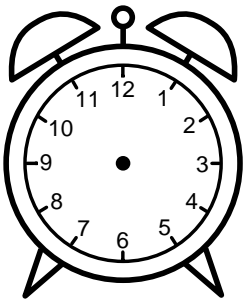

09:00

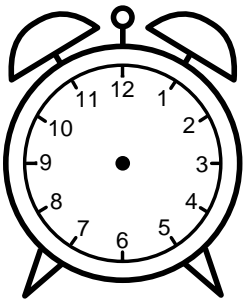

06:00

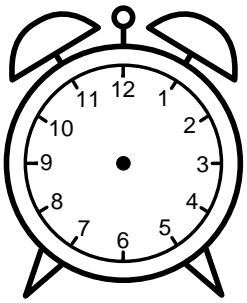

04:00

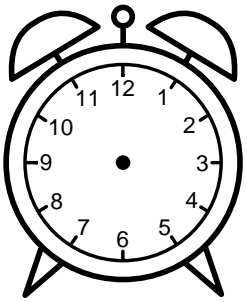

02:00

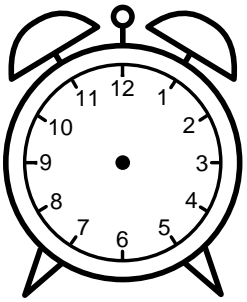

11:00

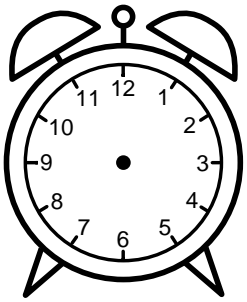

07:00

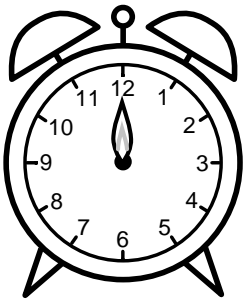

Hvad er klokken? Navn:_____ Klasse:_____

Se hvad klokken er under urene - tegn derefter de rigtige visere.

12:00

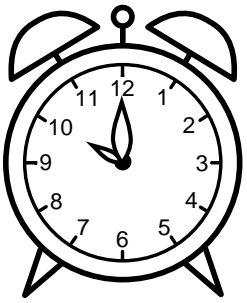

10:00

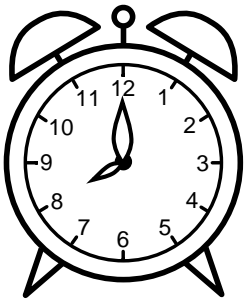

08:00

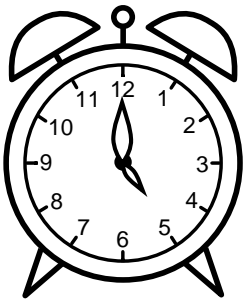

05:00

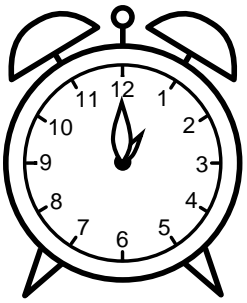

01:00

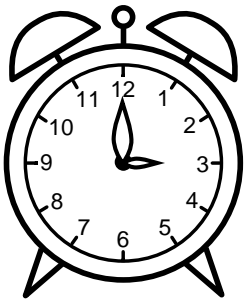

03:00

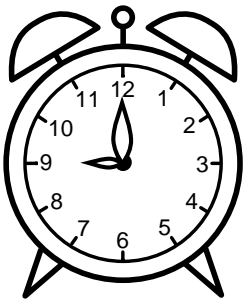

09:00

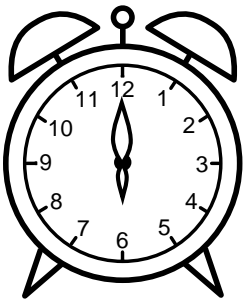

06:00

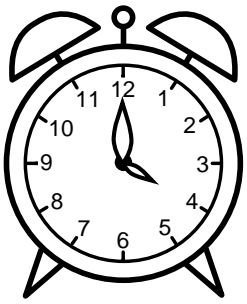

04:00

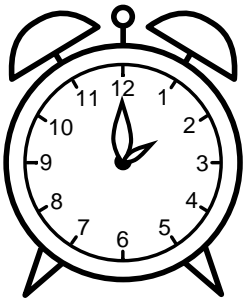

02:00

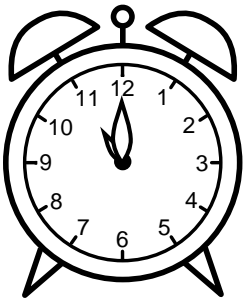

11:00

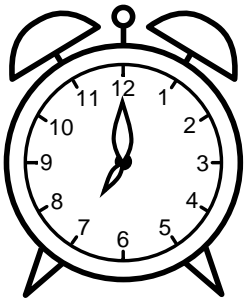

07:00

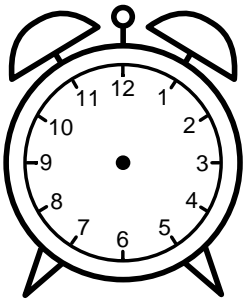

Hvad er klokken? Navn:_____ Klasse:_____

Se hvad klokken er under urene - tegn derefter de rigtige visere.

03:00

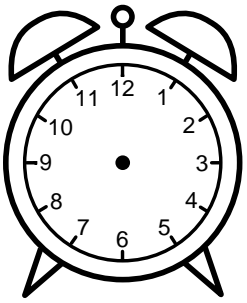

12:00

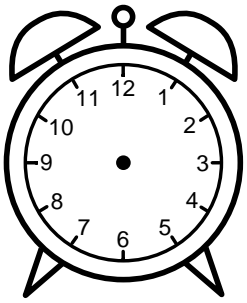

10:00

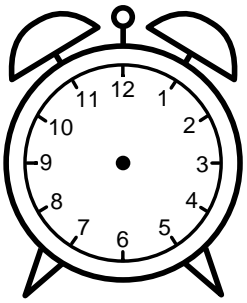

11:00

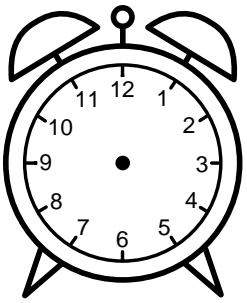

05:00

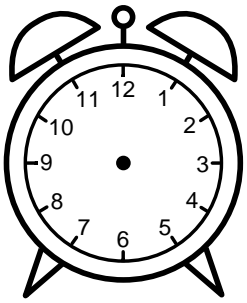

08:00

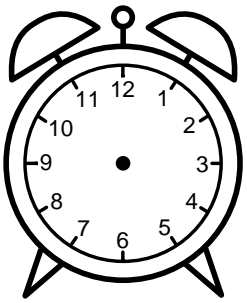

09:00

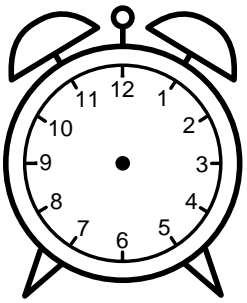

04:00

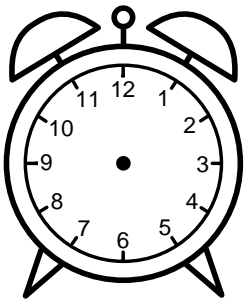

07:00

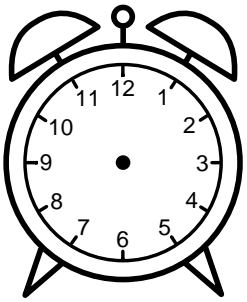

06:00

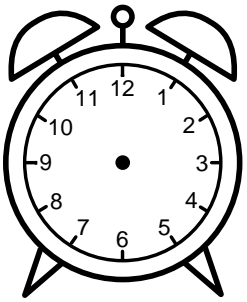

01:00

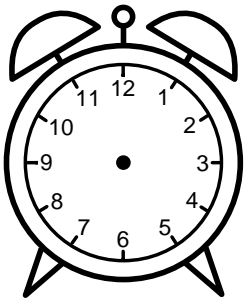

02:00

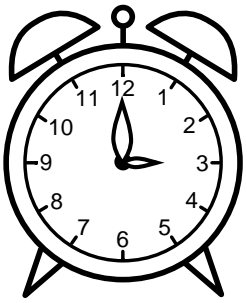

Hvad er klokken? Navn:_____ Klasse:_____

Se hvad klokken er under urene - tegn derefter de rigtige visere.

03:00

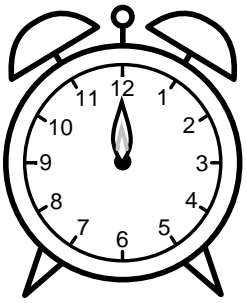

12:00

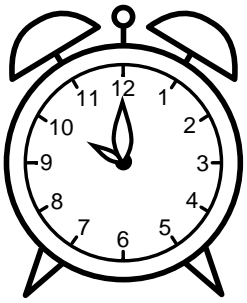

10:00

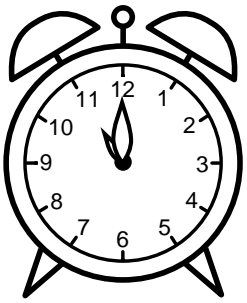

11:00

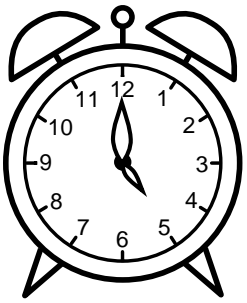

05:00

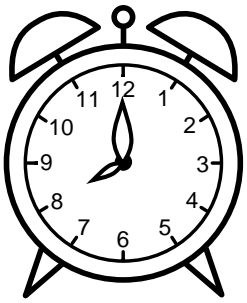

08:00

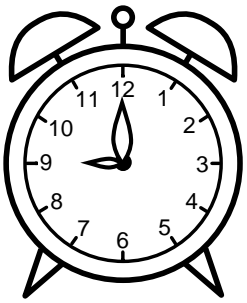

09:00

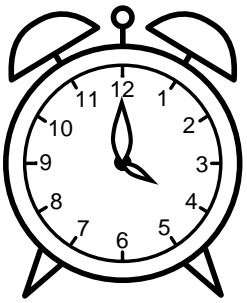

04:00

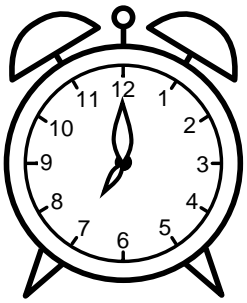

07:00

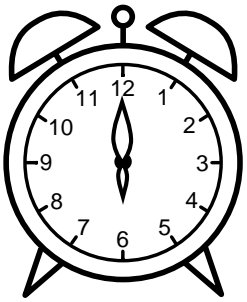

06:00

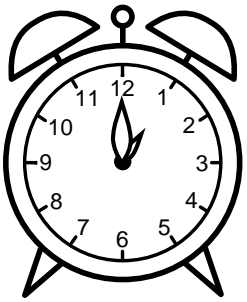

01:00

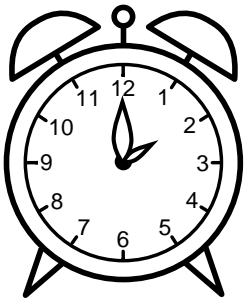

02:00

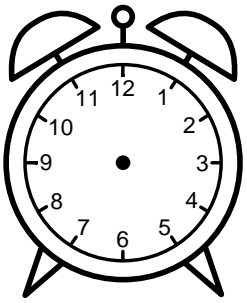

Hvad er klokken? Navn:_____ Klasse:_____

Se hvad klokken er under urene - tegn derefter de rigtige visere.

01:00

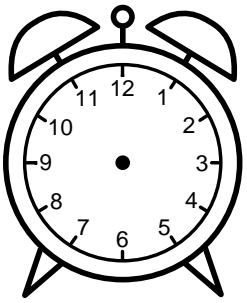

08:00

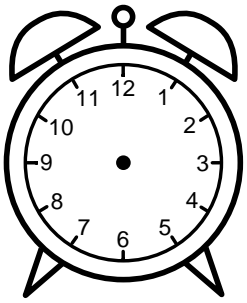

07:00

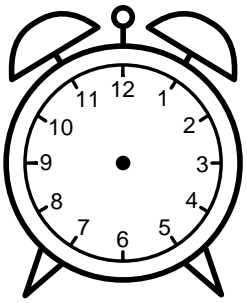

11:00

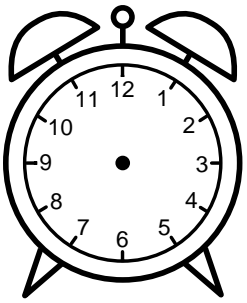

12:00

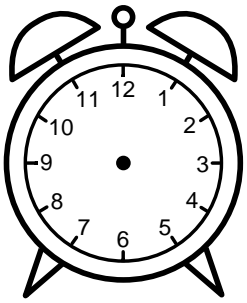

03:00

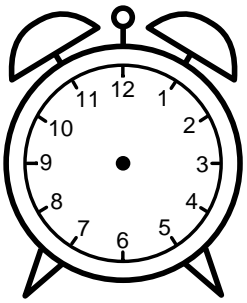

04:00

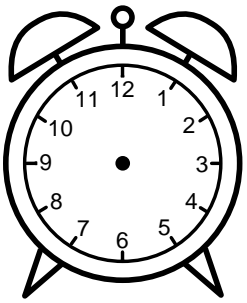

02:00

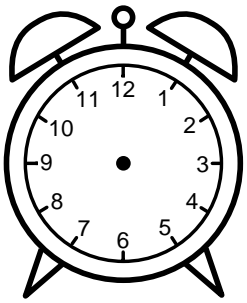

09:00

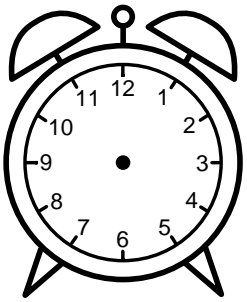

06:00

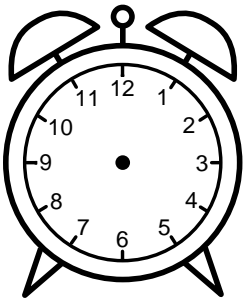

05:00

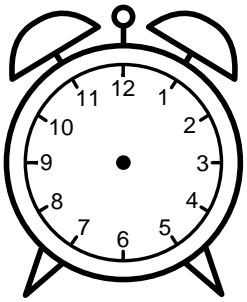

10:00

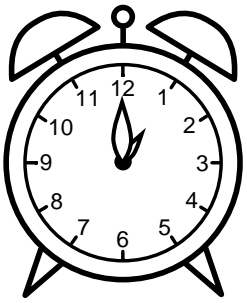

Hvad er klokken? Navn:_____ Klasse:_____

Se hvad klokken er under urene - tegn derefter de rigtige visere.

01:00

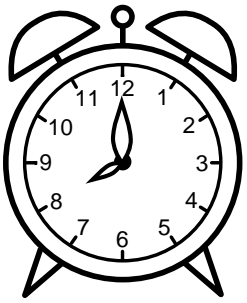

08:00

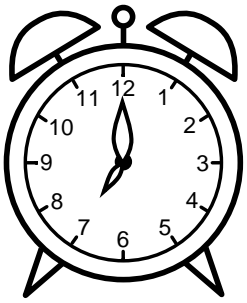

07:00

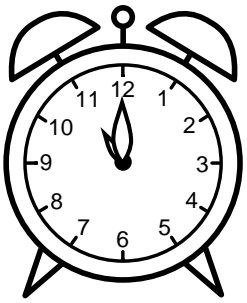

11:00

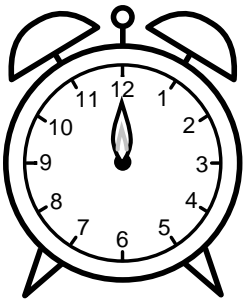

12:00

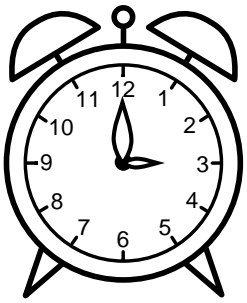

03:00

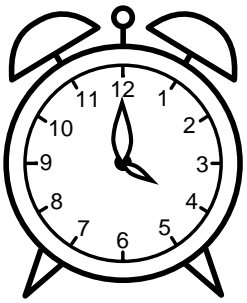

04:00

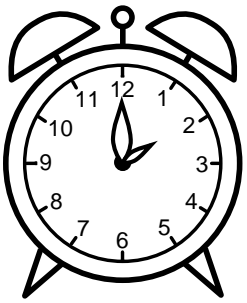

02:00

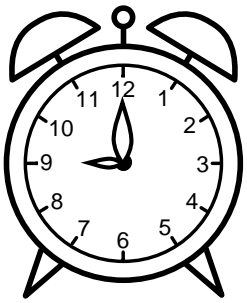

09:00

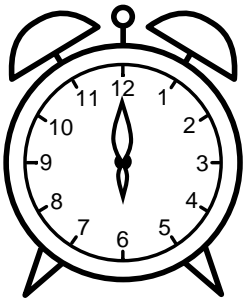

06:00

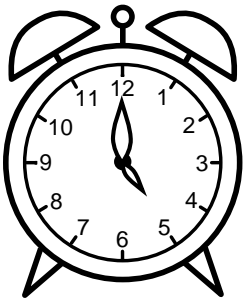

05:00

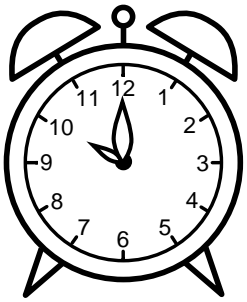

10:00

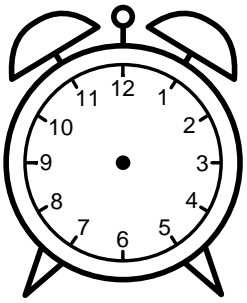

Hvad er klokken? Navn:_____ Klasse:_____

Se hvad klokken er under urene - tegn derefter de rigtige visere.

01:00

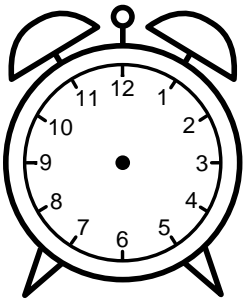

04:00

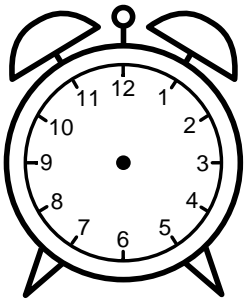

07:00

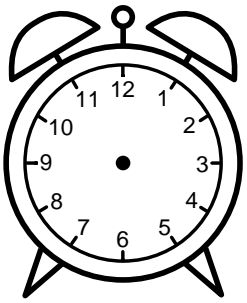

10:00

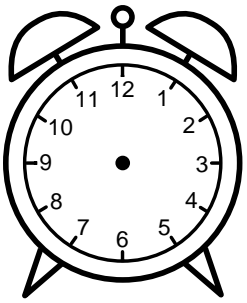

09:00

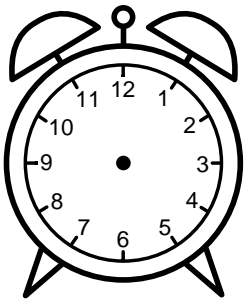

08:00

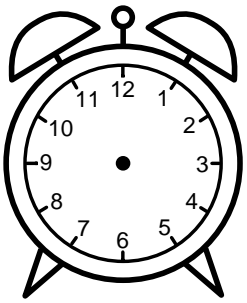

12:00

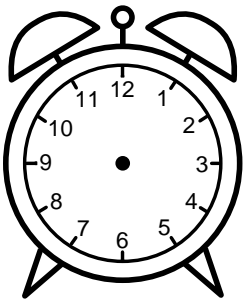

06:00

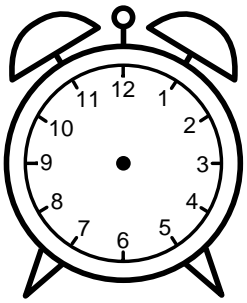

11:00

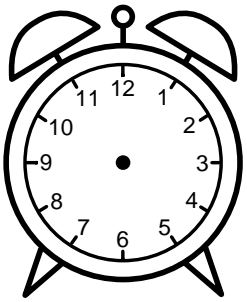

03:00

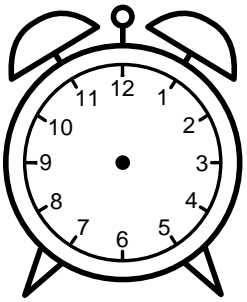

02:00

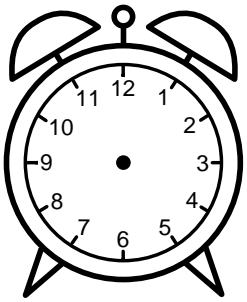

05:00

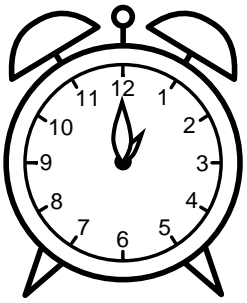

Hvad er klokken? Navn:_____ Klasse:_____

Se hvad klokken er under urene - tegn derefter de rigtige visere.

01:00

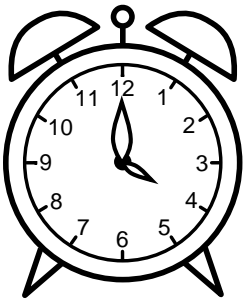

04:00

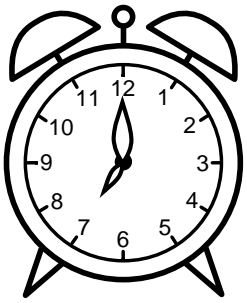

07:00

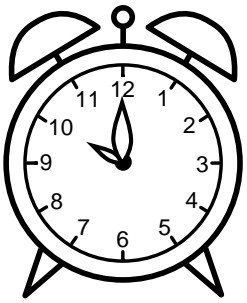

10:00

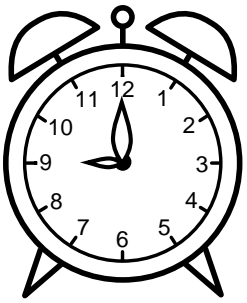

09:00

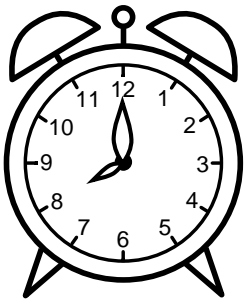

08:00

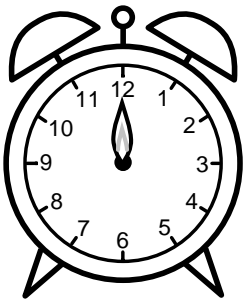

12:00

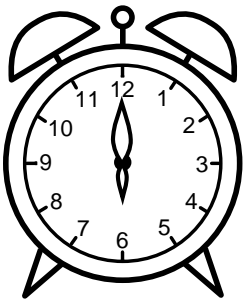

06:00

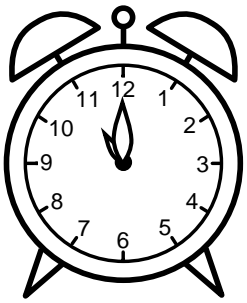

11:00

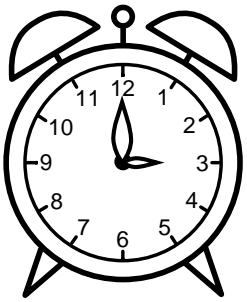

03:00

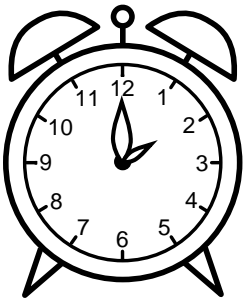

02:00

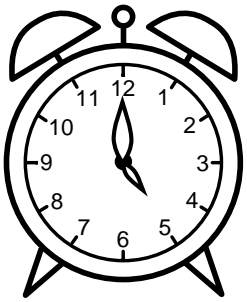

05:00

Hvad er klokken? Navn:_____ Klasse:_____

Se hvad klokken er under urene - tegn derefter de rigtige visere.

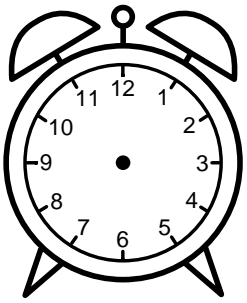

01:00

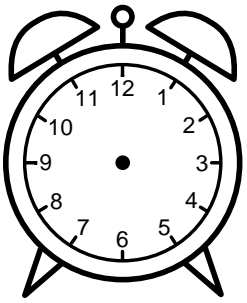

03:00

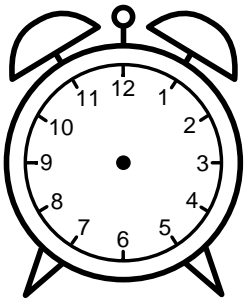

07:00

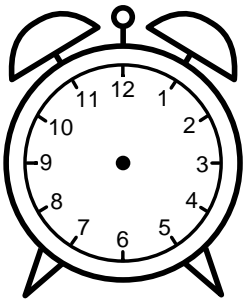

05:00

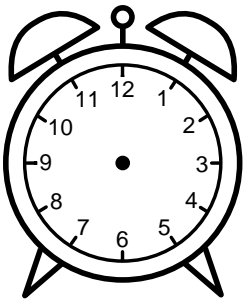

09:00

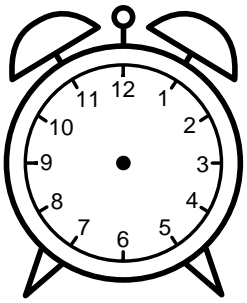

11:00

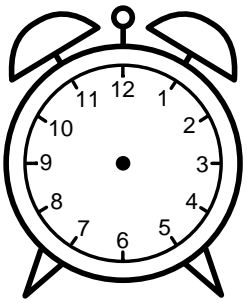

10:00

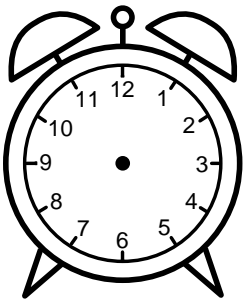

04:00

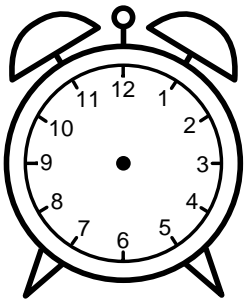

02:00

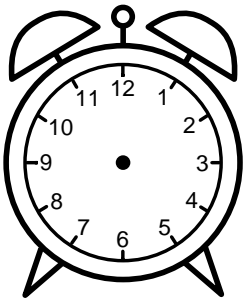

08:00

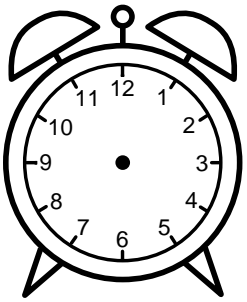

06:00

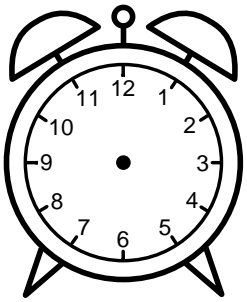

12:00

Hvad er klokken? Navn:_____ Klasse:_____

Se hvad klokken er under urene - tegn derefter de rigtige visere.

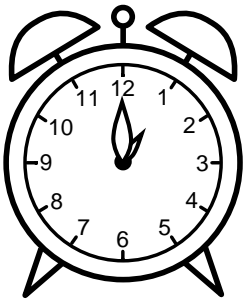

01:00

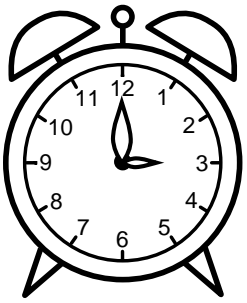

03:00

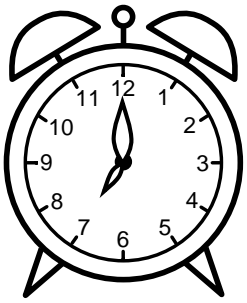

07:00

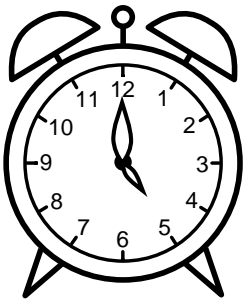

05:00

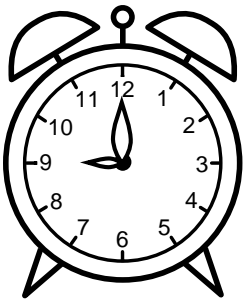

09:00

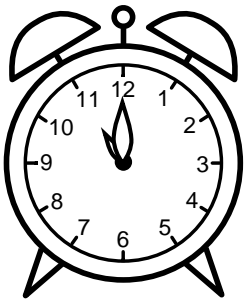

11:00

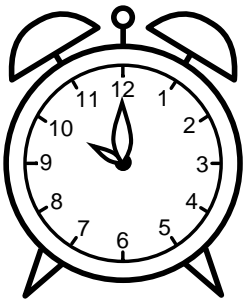

10:00

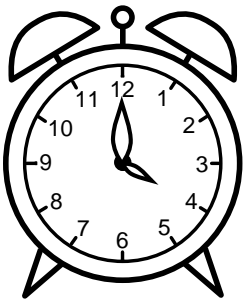

04:00

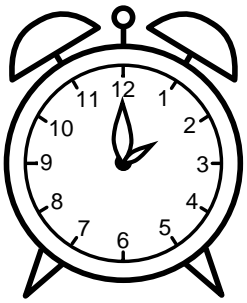

02:00

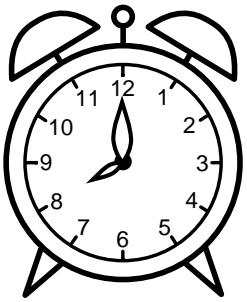

08:00

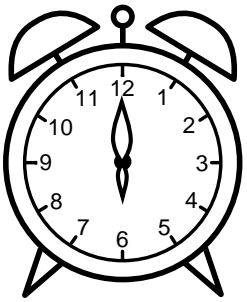

06:00

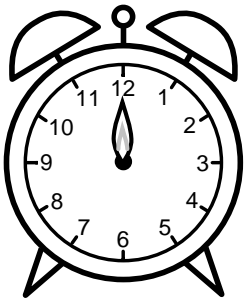

12:00

Hvad er klokken? Navn:_____ Klasse:_____

Se hvad klokken er under urene - tegn derefter de rigtige visere.

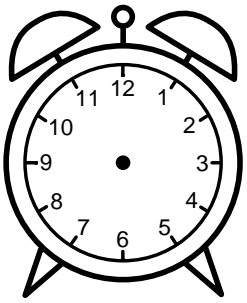

12:00

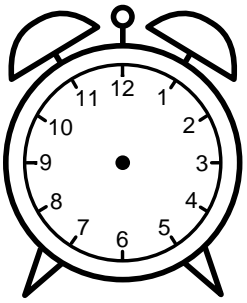

01:00

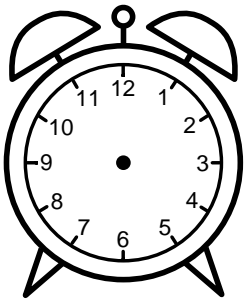

10:00

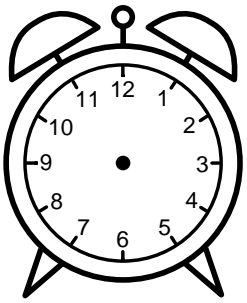

06:00

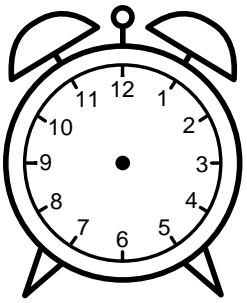

09:00

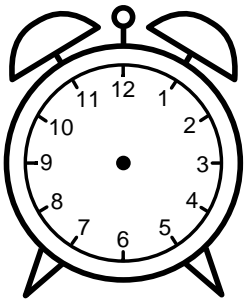

07:00

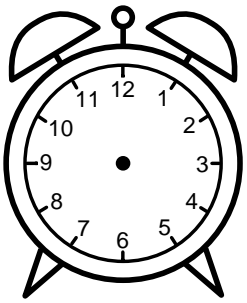

11:00

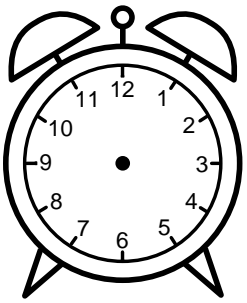

02:00

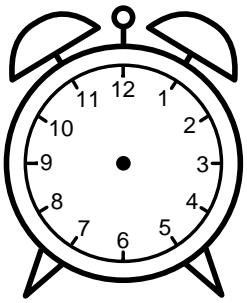

05:00

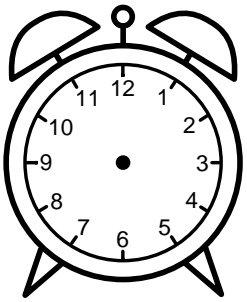

04:00

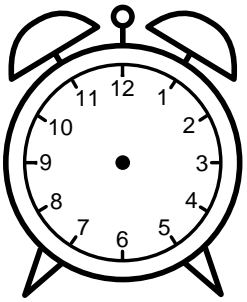

03:00

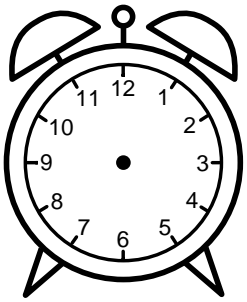

08:00

Hvad er klokken? Navn:_____ Klasse:_____

Se hvad klokken er under urene - tegn derefter de rigtige visere.

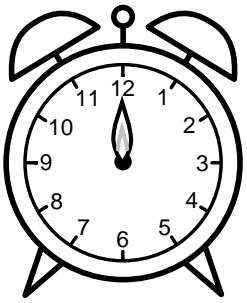

12:00

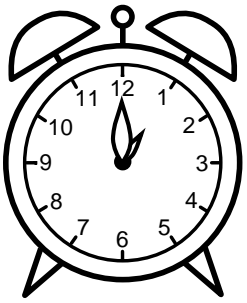

01:00

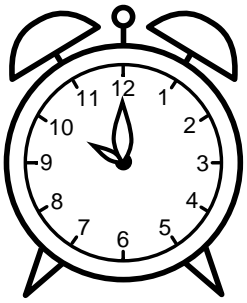

10:00

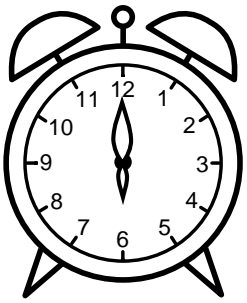

06:00

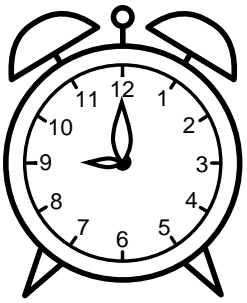

09:00

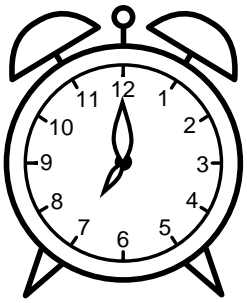

07:00

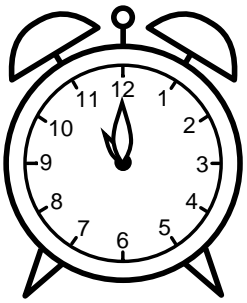

11:00

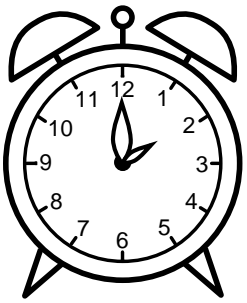

02:00

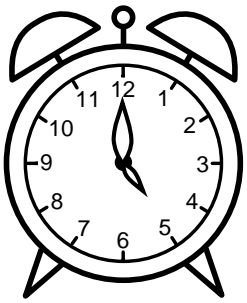

05:00

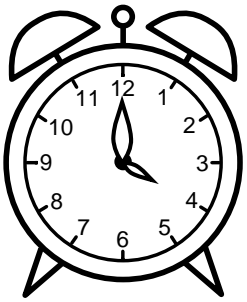

04:00

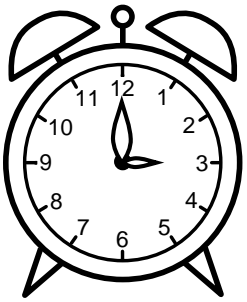

03:00

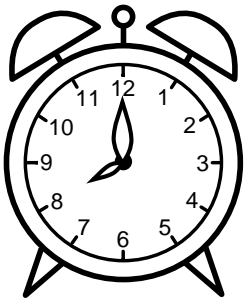

08:00